SPMG

MHA

Matamataig Heinemann Alba

2

Cumadh, Tomhas agus Làimhseachad Dàta

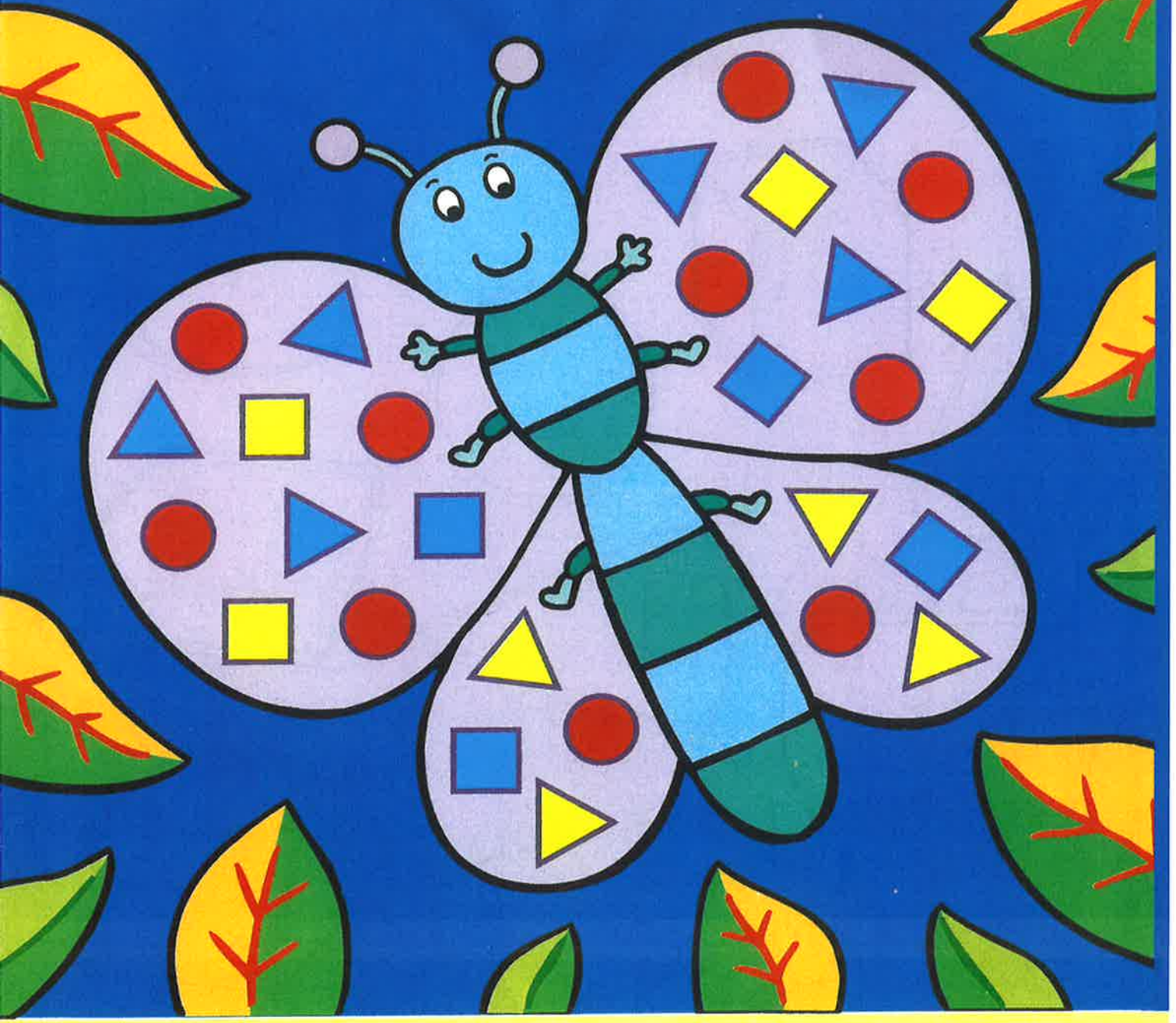

Ainm _____

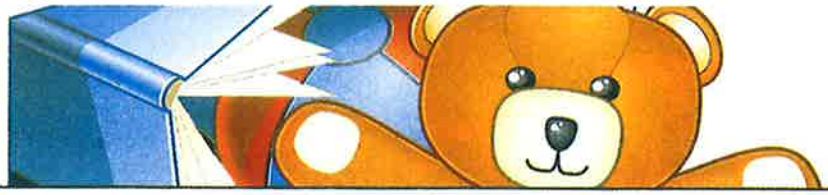

Cuir dath.

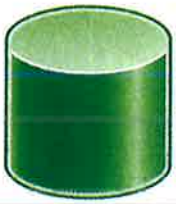

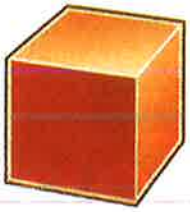

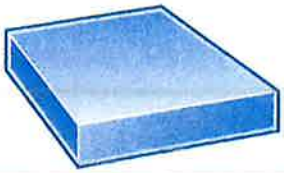

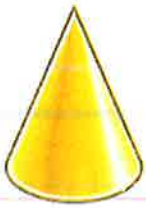

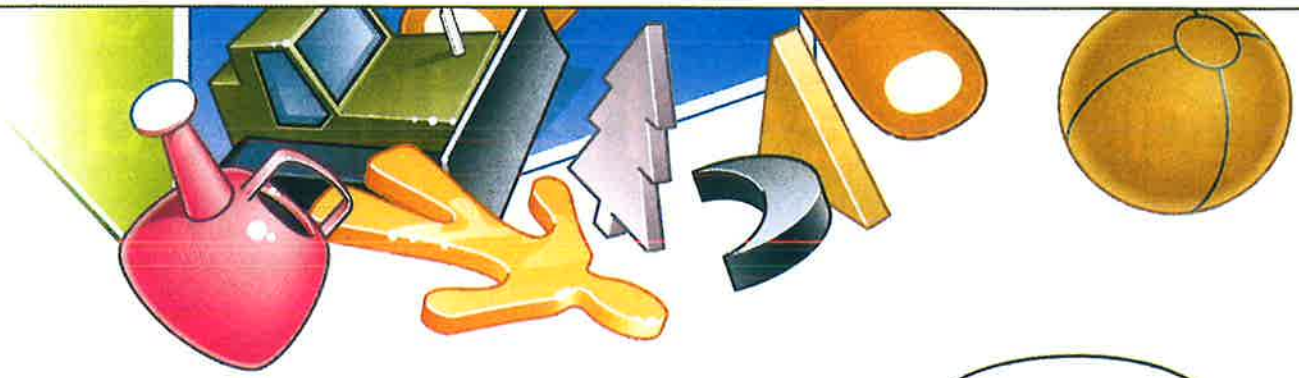

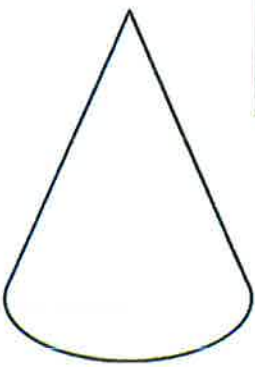

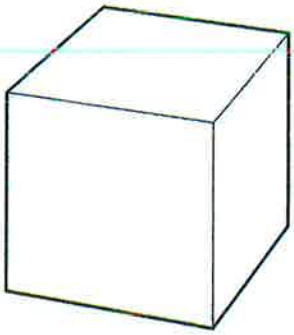

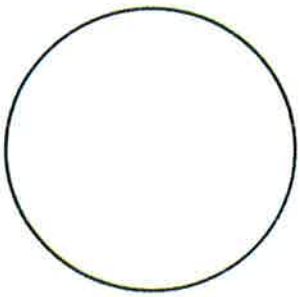

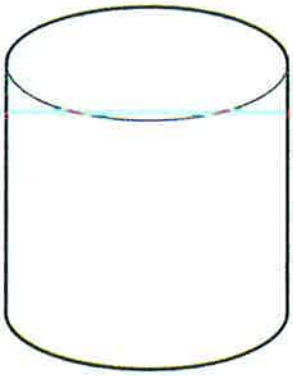

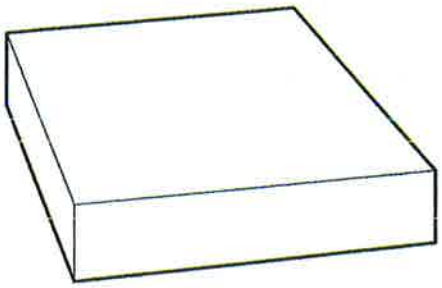

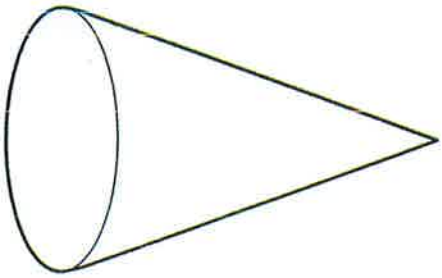

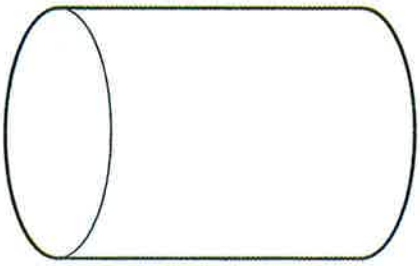

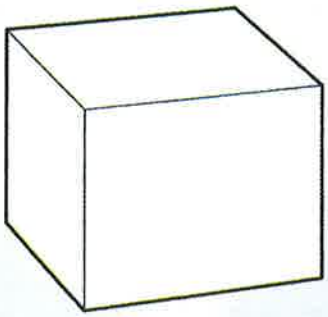

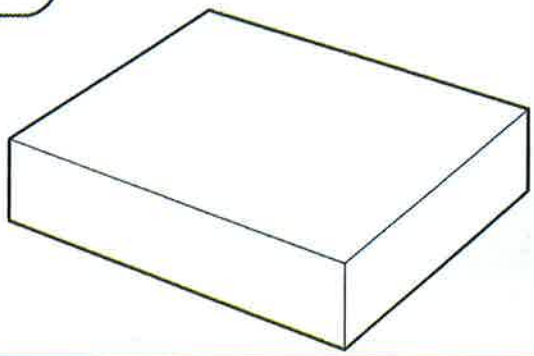

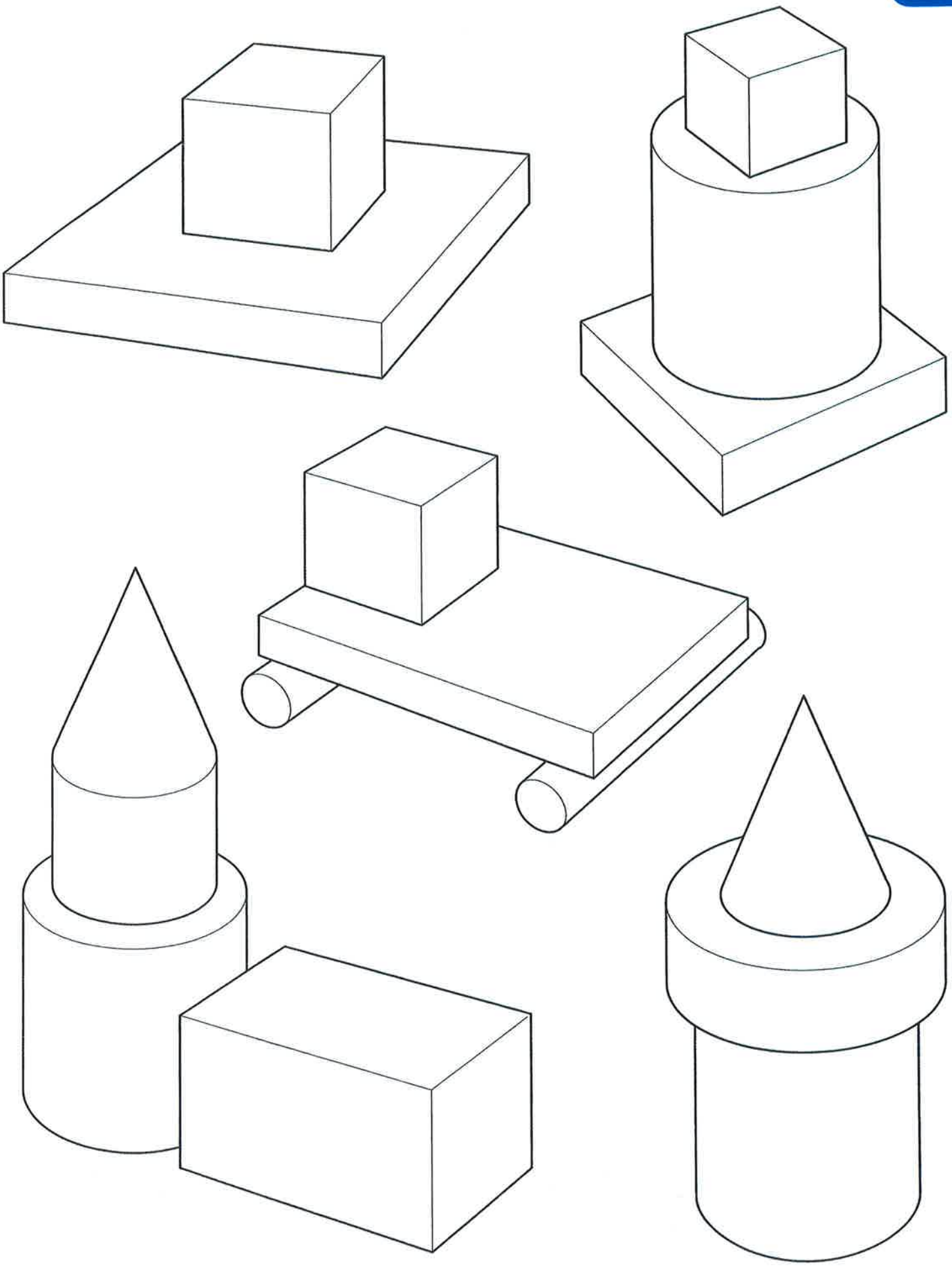

Cuir dath.

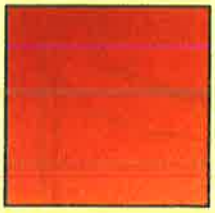

ceàrnag

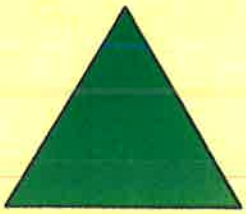

triantan

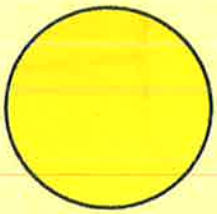

cearcall

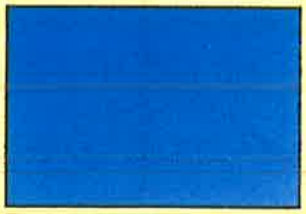

ceart-cheàrnach

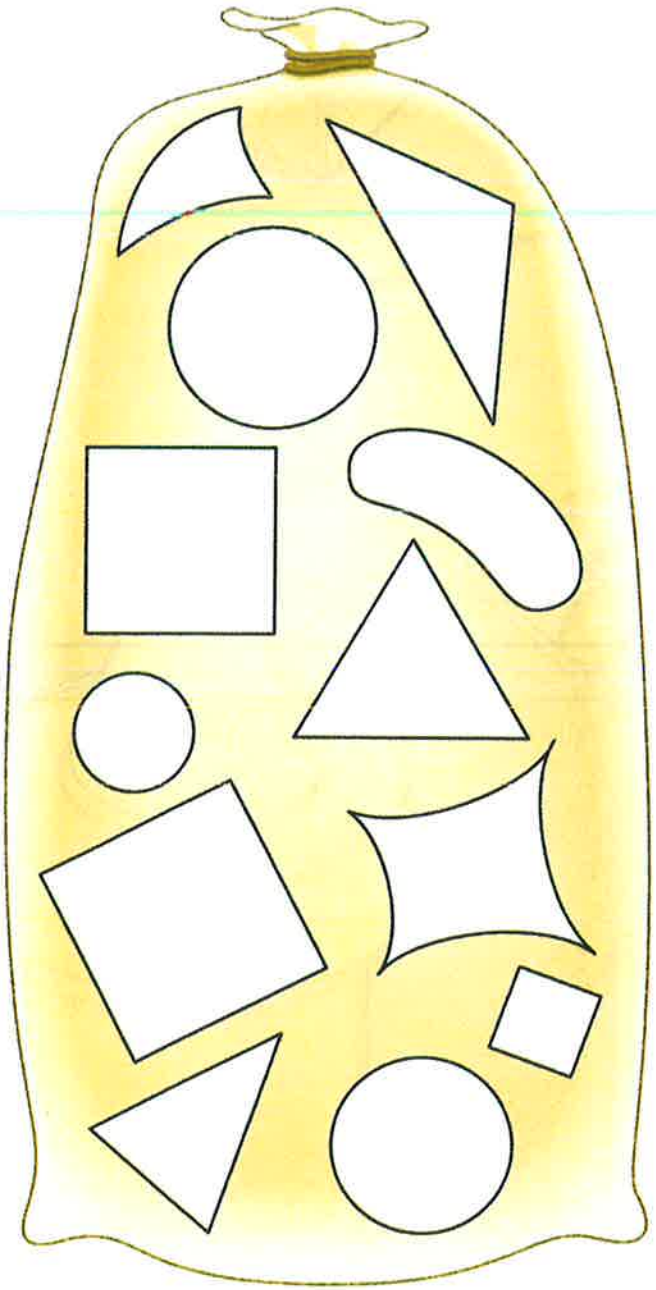

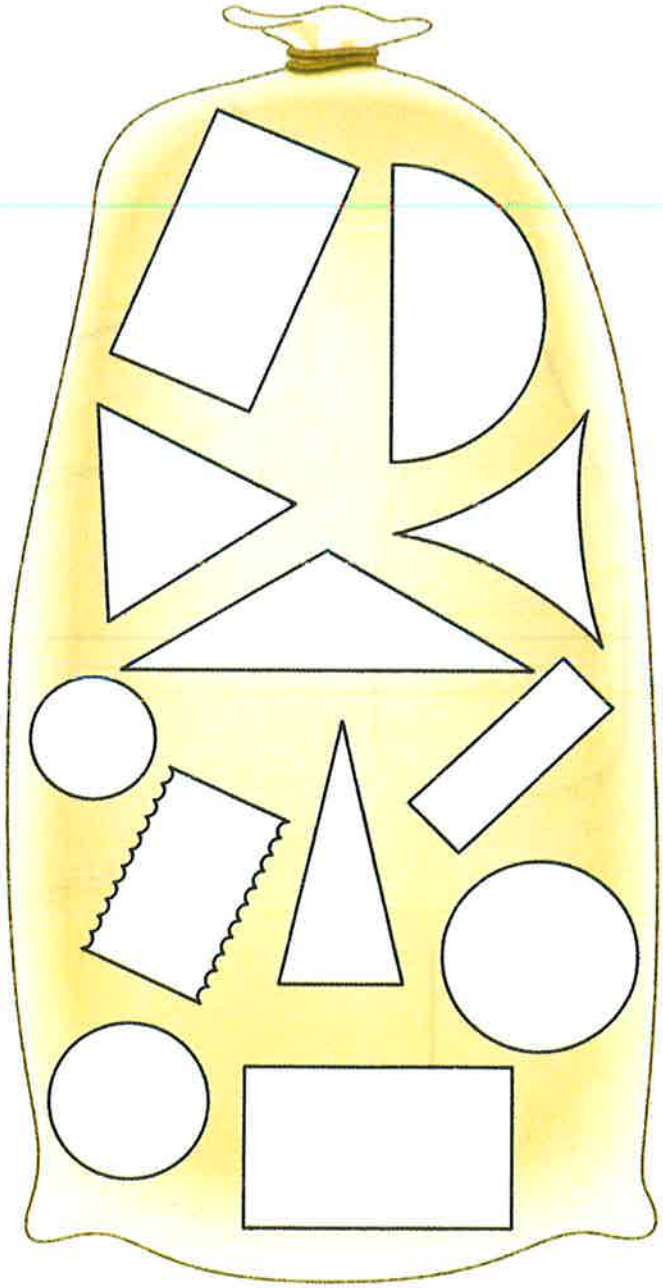

Maids.

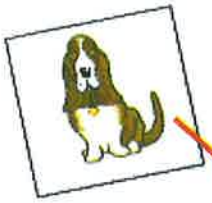
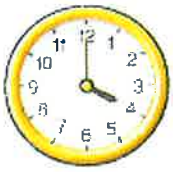
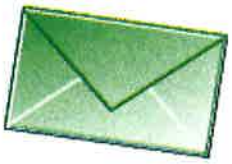
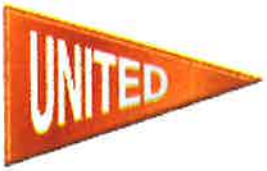

cearcall ceàrnag ceart-cheàrnach triantan

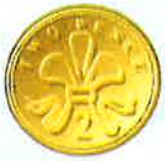
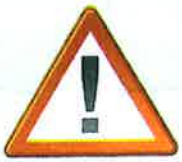
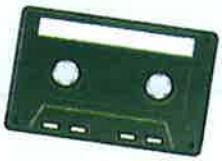
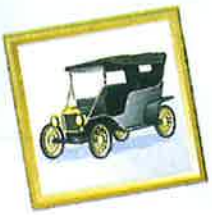

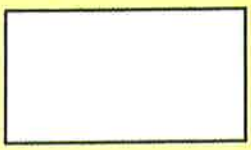

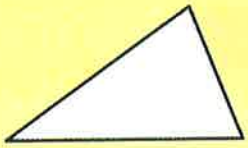

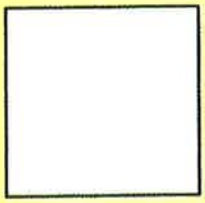

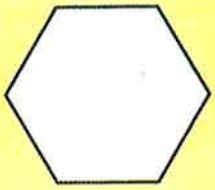

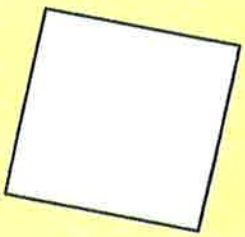

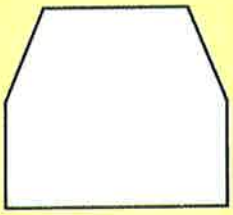

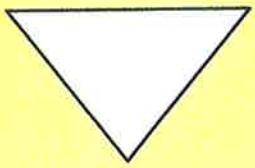

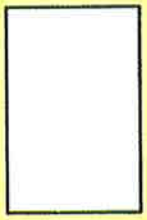

Cia mheud taobh?

Cuir dath ■ air na ceàrnagan.

Cuir dath ▲ air na triantain.

Cuir dath. 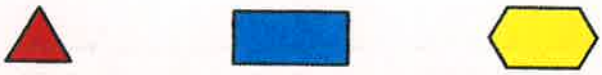

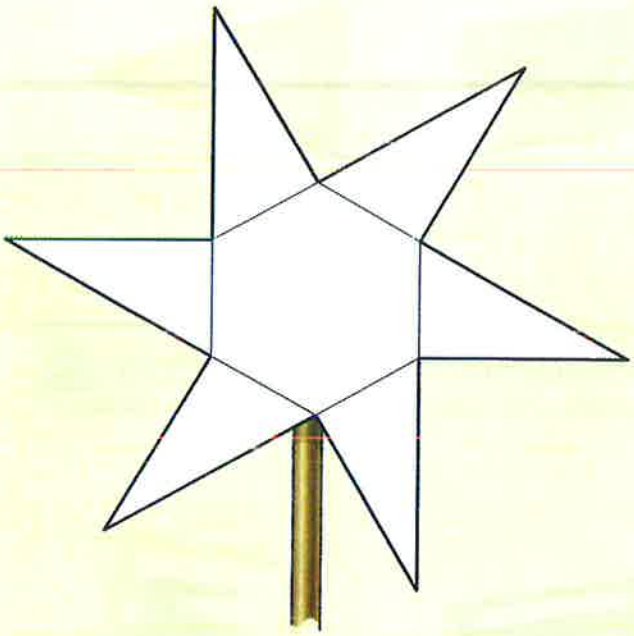

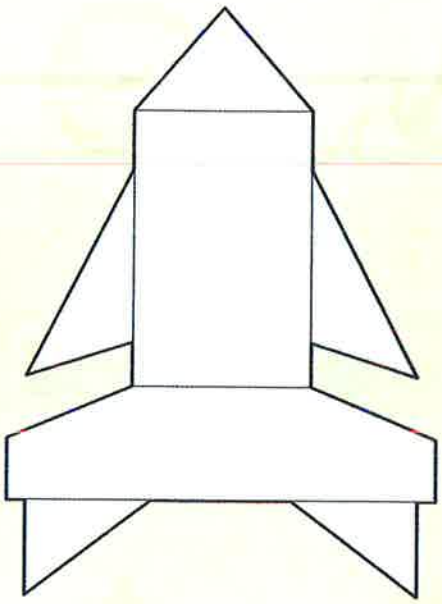

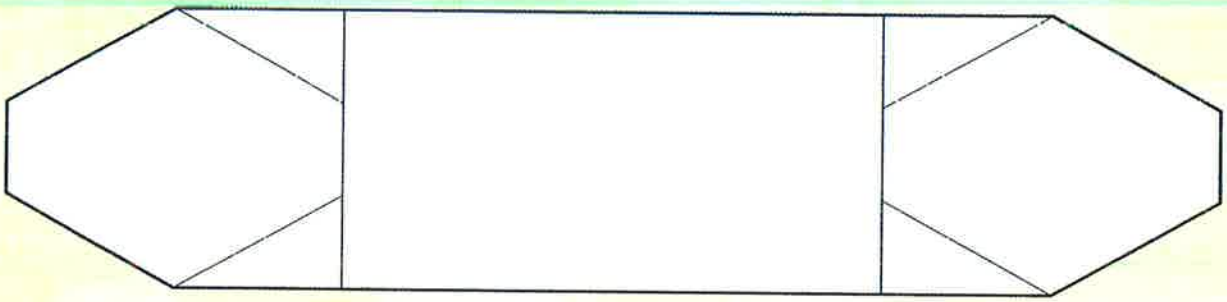

Cia mheud? 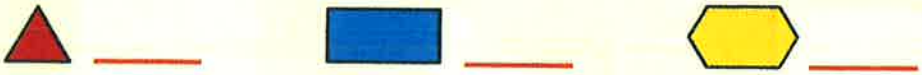

Ceangail na spotan. Cuir dath air an 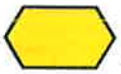 .

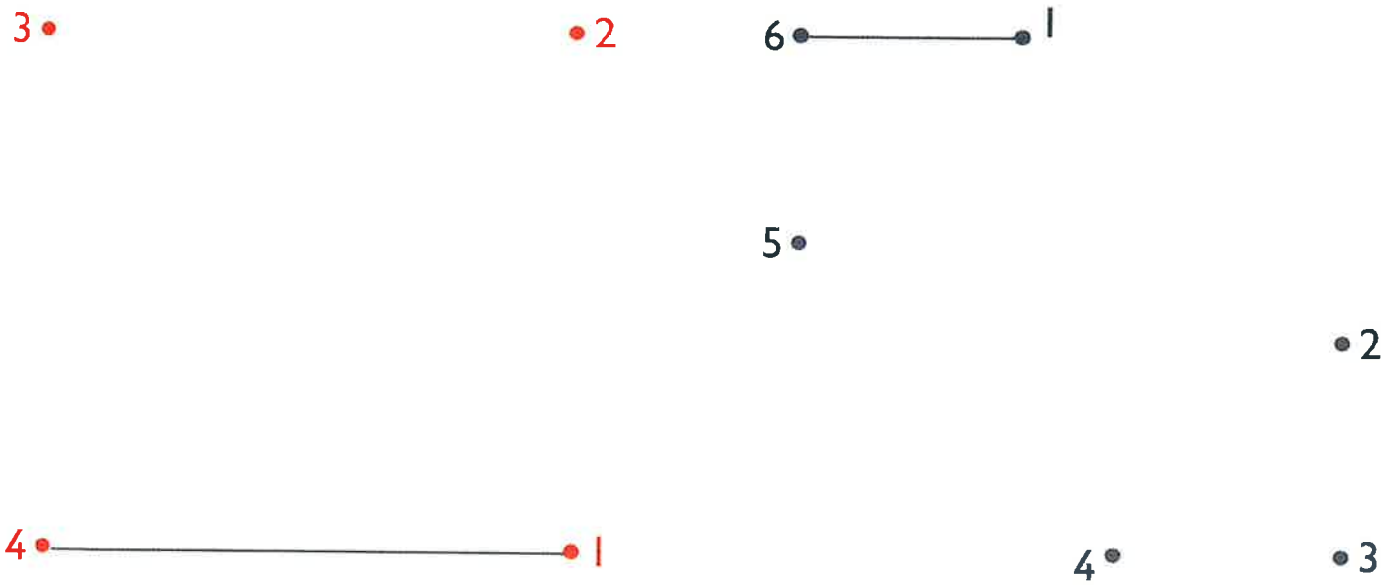

Cuir crìoch.

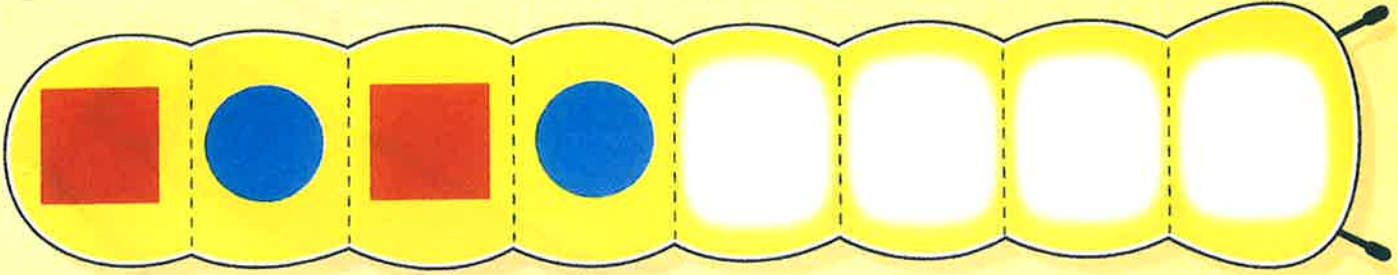

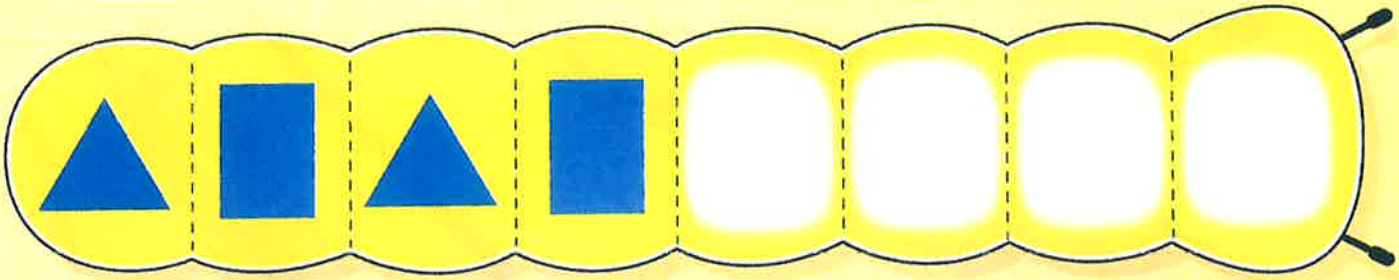

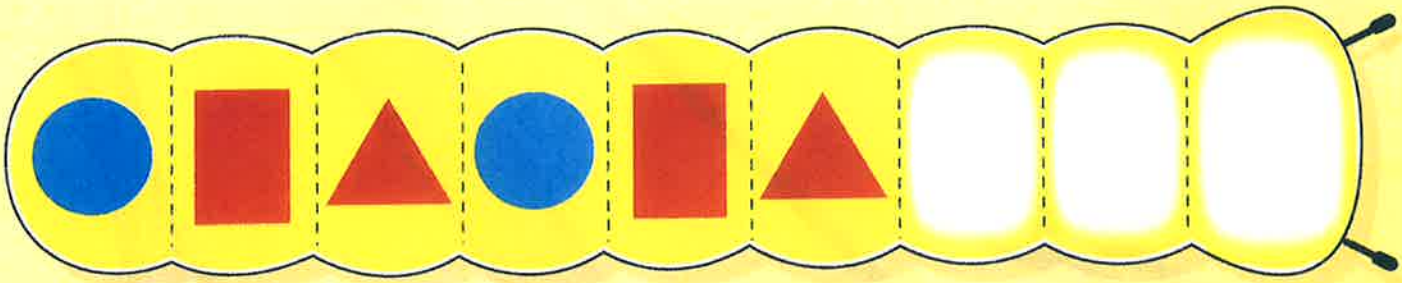

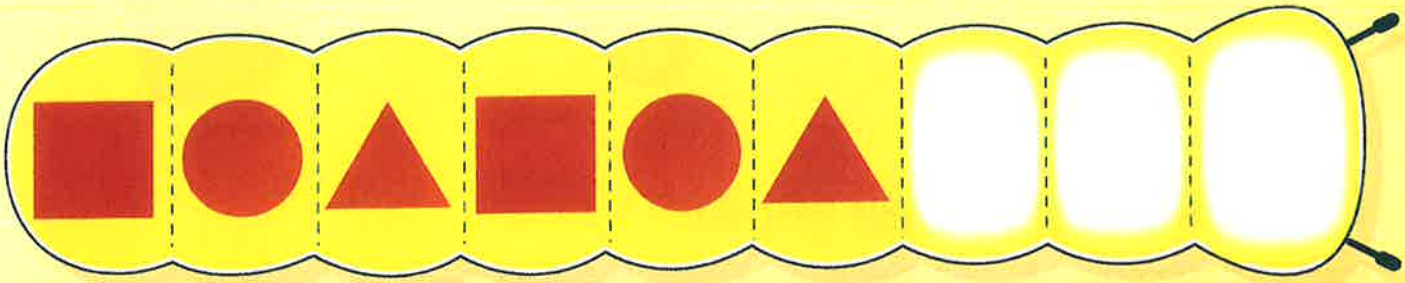

Dèan pàtran.

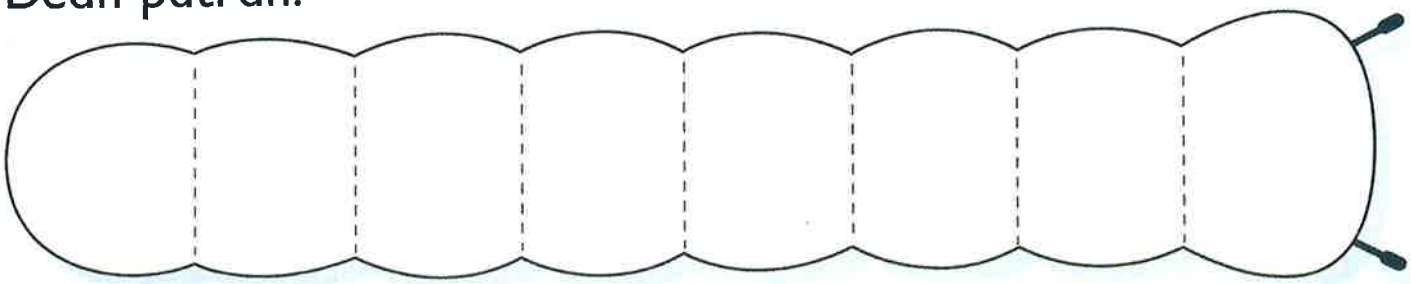

Cuir ✓ air rudan a tha nas fhaide na do

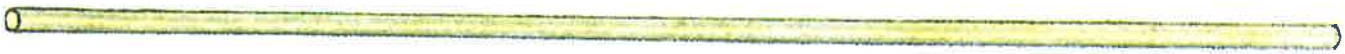

Dèan dealbh de shràbh nas giorra?

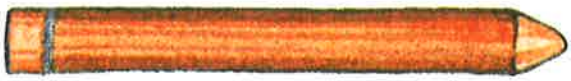

Dèan dealbh de chreidhean nas fhaide?

Cuir ✓ air an fhear

as àirde

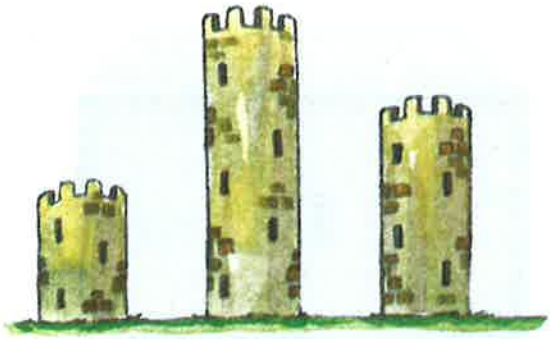

as giorra

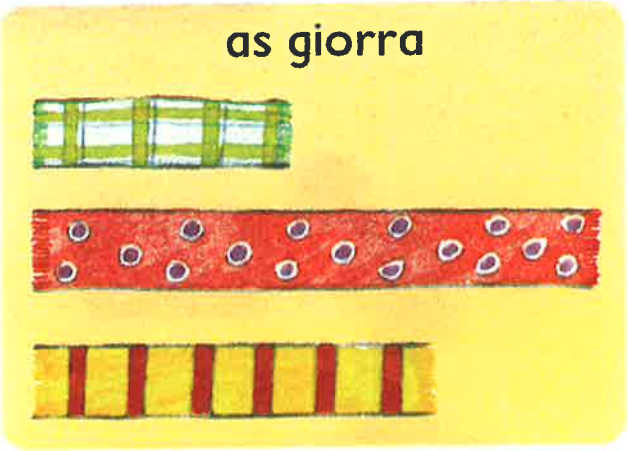

Dèan dealbh de bhalach nas giorra na Anna.

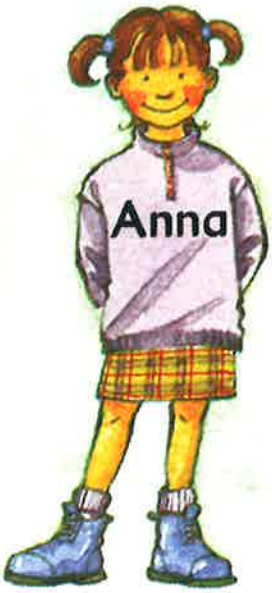

Dèan dealbh de nighean nas àirde na Anna.

Cò as àirde sa chlas agad?

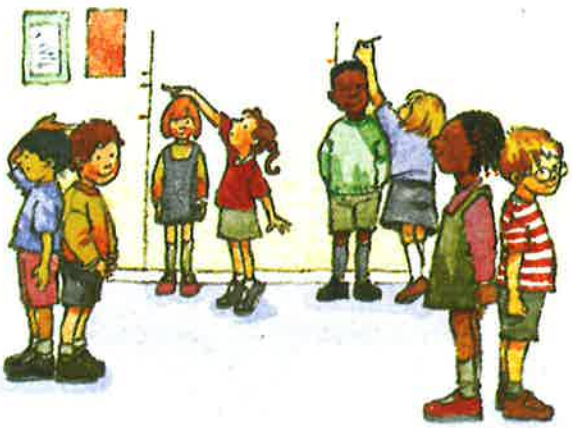

Dèan rannsachadh.

Faid: as àirde, as giorra, nas àirde na, nas giorra na

Tomhais le do 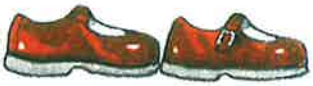

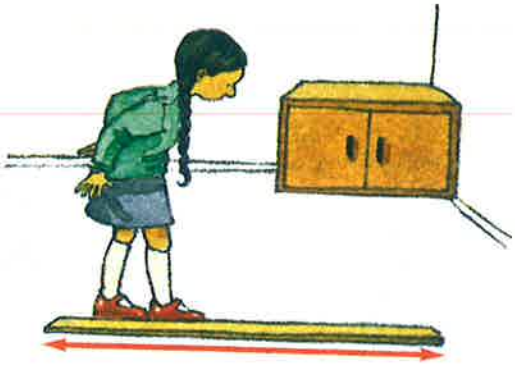

mu ☐ ceumannan

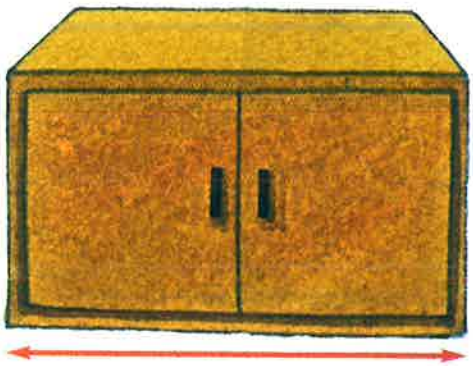

mu ☐ ceumannan

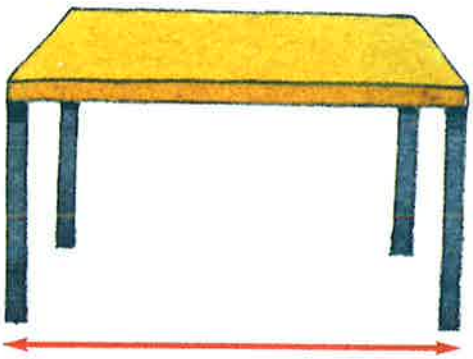

mu ☐ ceumannan

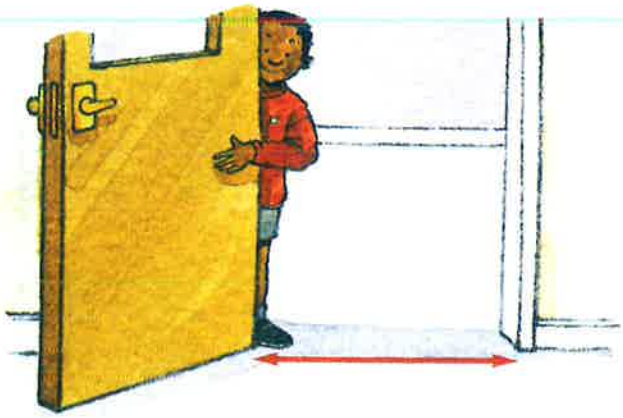

mu ☐ ceumannan

Cuir ✓ air an fhear as fhaide.

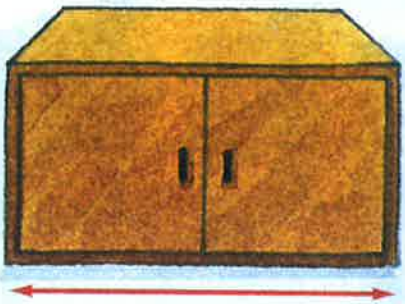

no

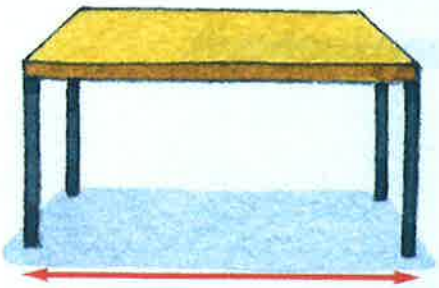

Tomhais le do 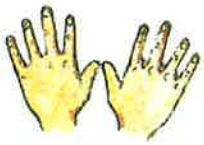 .

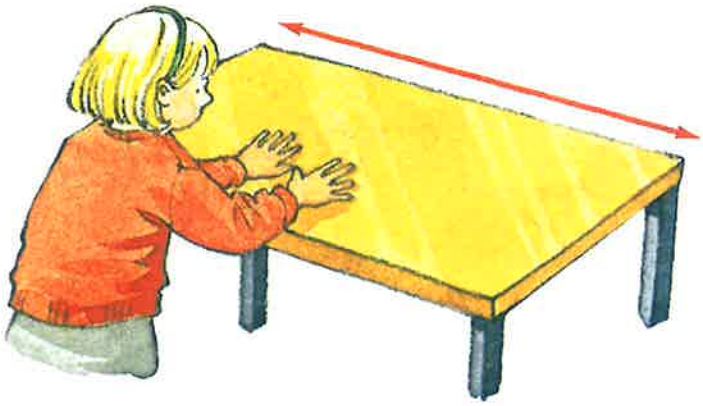

mu ☐ rèisean

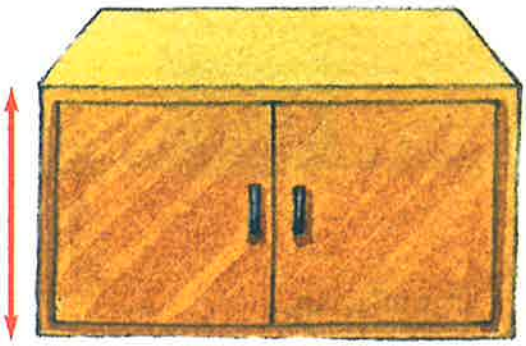

mu ☐ rèisean

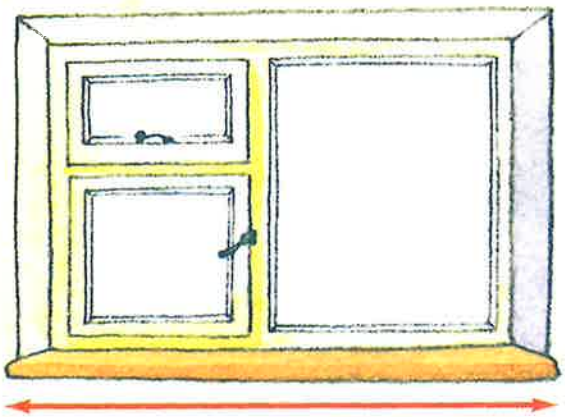

mu ☐ rèisean

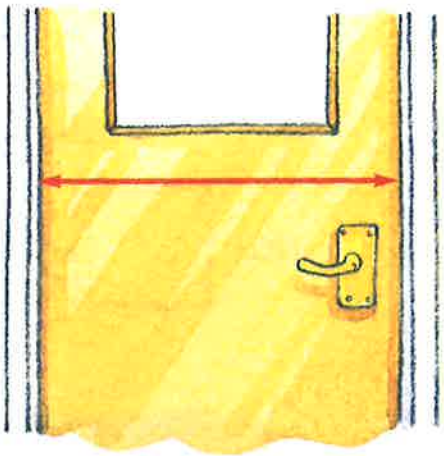

mu ☐ rèisean

Cuir ✓ air an fhear as giorra.

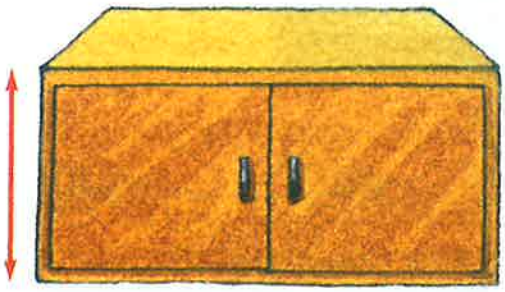

no

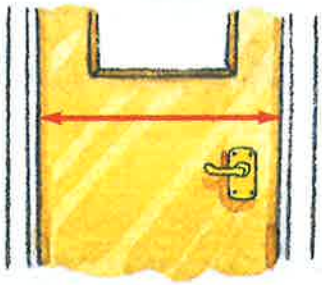

Dè cho fada?

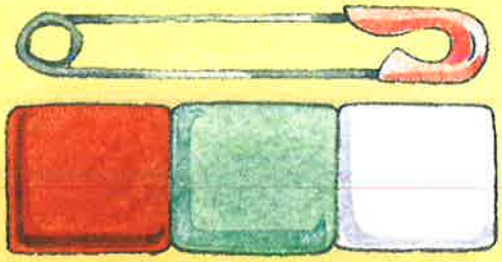

mu ☐ ciùban

Tomhais.

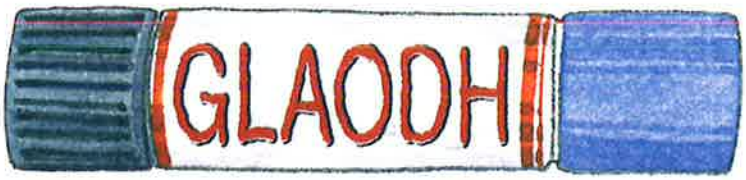

mu ☐ ciùban

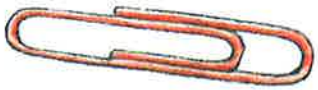

mu ☐ chiùb

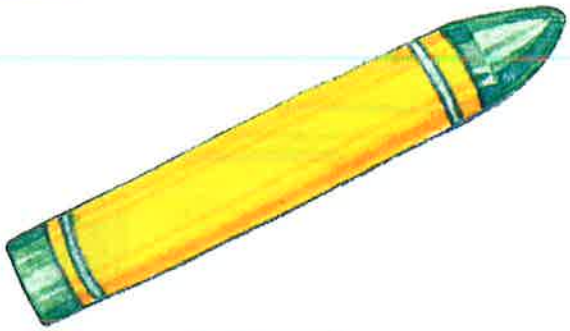

mu ☐ ciùban

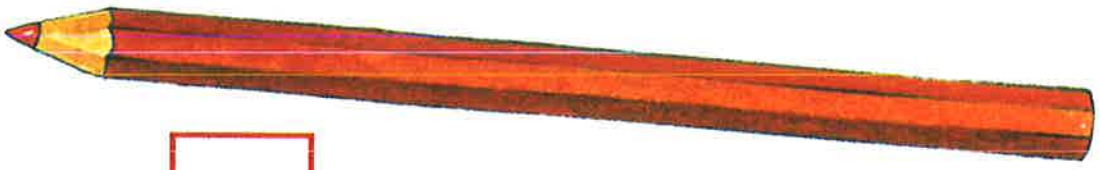

mu ☐ ciùban

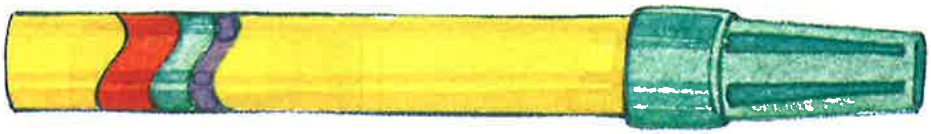

mu ☐ ciùban

Cuir ✓ air an fhear as fhaide.

Tomhais le sràbhan.

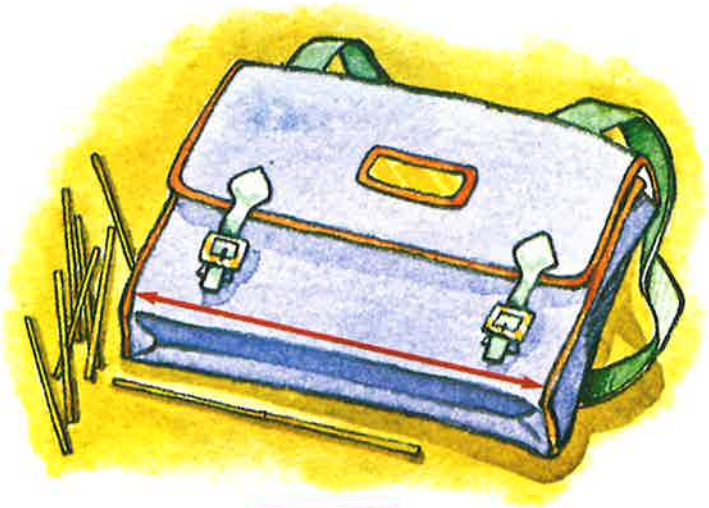

mu ☐ shràbh

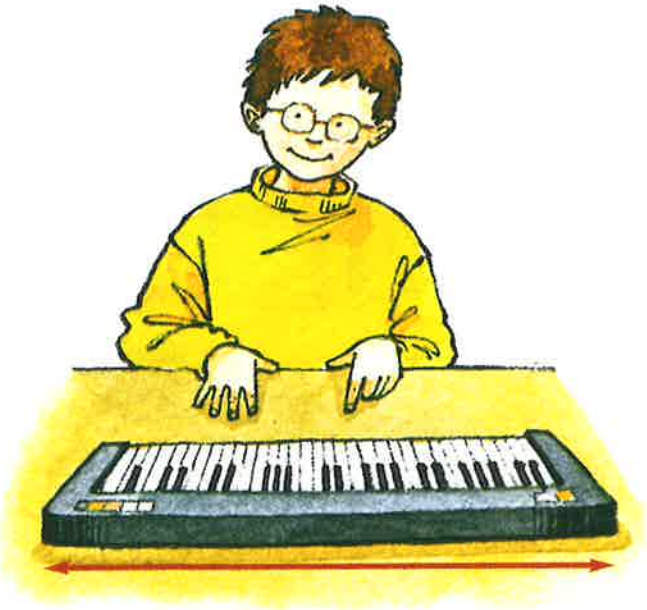

mu ☐ sràbhan

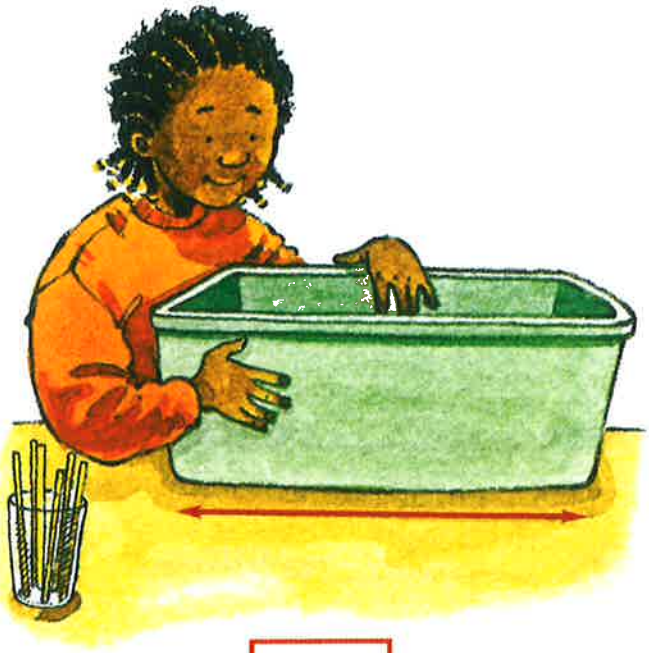

mu ☐ sràbhan

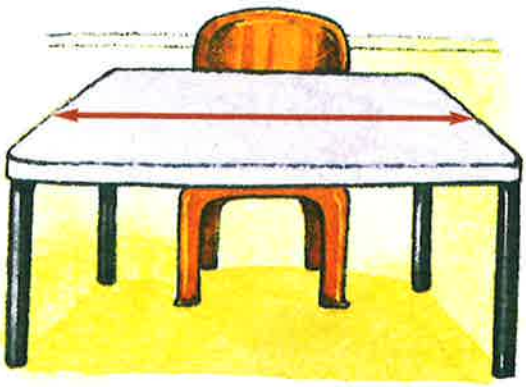

mu ☐ sràbhan

Cuir ✓ air an rud as giorra.

Dè chleachdadh tu airson tomhais?

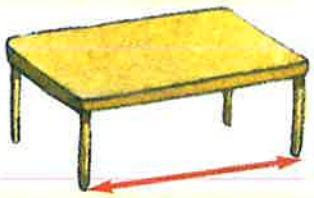

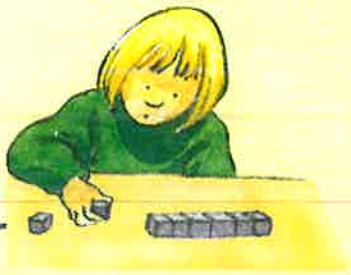

ciùban

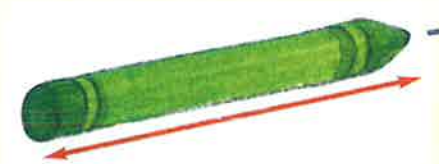

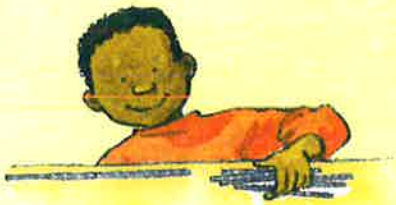

sràbhan

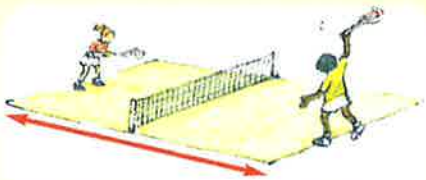

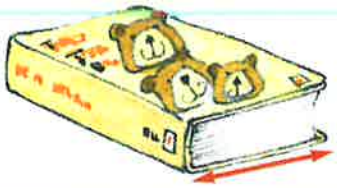

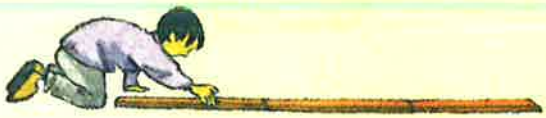

maidean

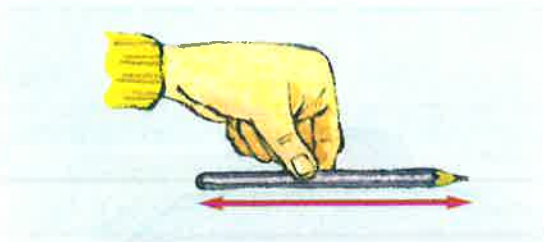

Tuairmse _____ ciùban

Tomhas _____ ciùban

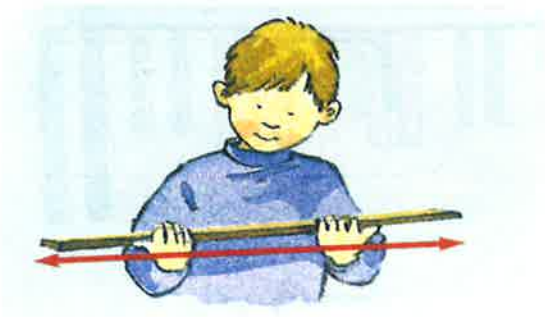

Tuairmse _____ sràbhan

Tomhas _____ sràbhan

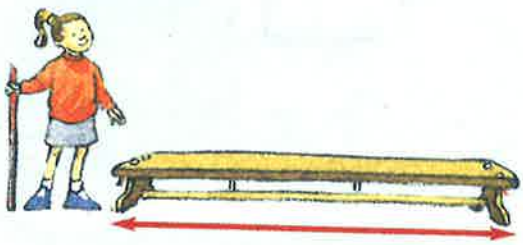

Tuairmse _____ maidean

Tomhas _____ maidean

Cuir ✓ air an rud

as truime

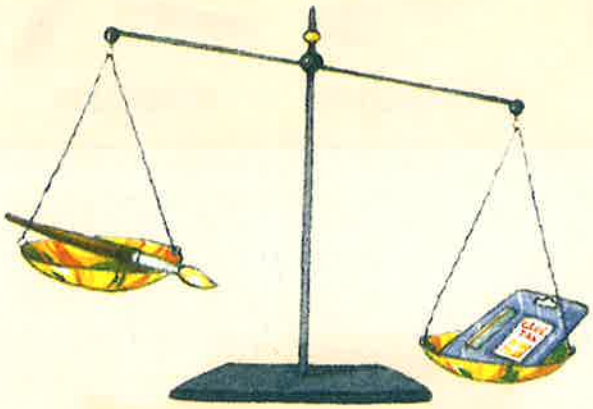

as aotruime

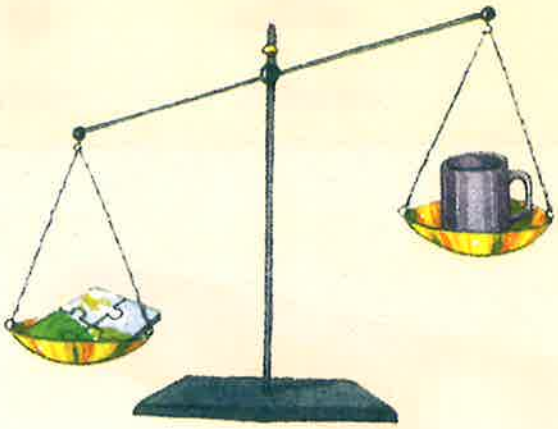

Cleachd 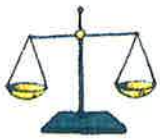 .

Cuir ✓ air an rud as truime.

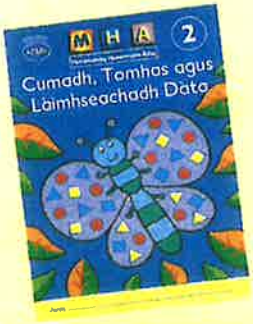

no

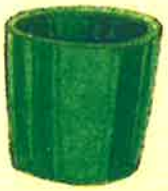

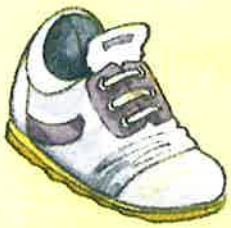

no

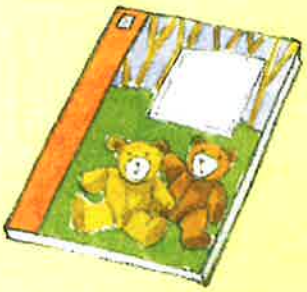

Cuir ✓ air an rud as aotruime.

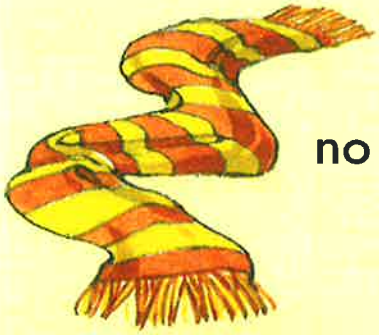

no

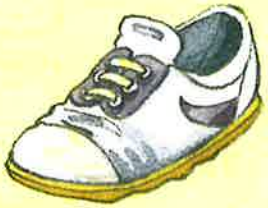

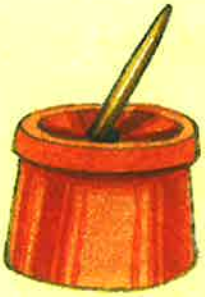

no

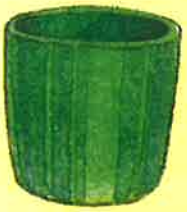

Cleachd.

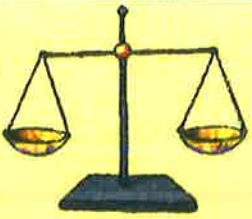

meidh

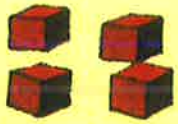

ciùban

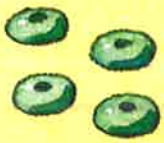

grìogagan

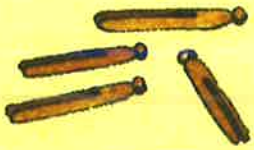

cnagan

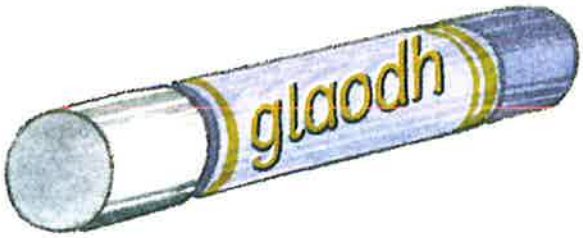

Tomhais.

☐ ciùban

☐ grìogagan

☐ cnagan

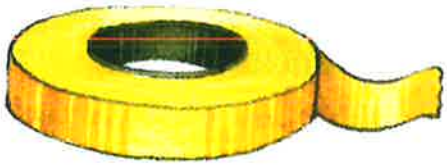

☐ ciùban

☐ grìogagan

☐ cnagan

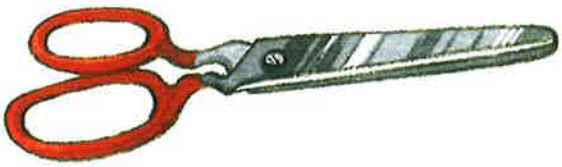

☐ ciùban

☐ grìogagan

☐ cnagan

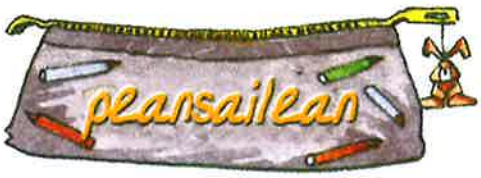

☐ ciùban

☐ grìogagan

☐ cnagan

Cleachd

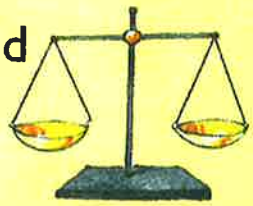

meidh

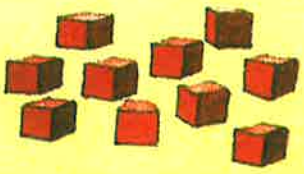

ciùban

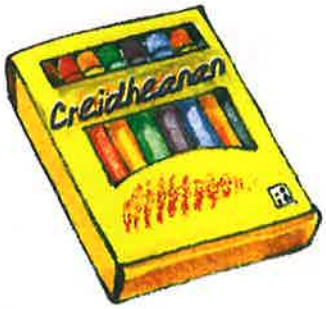

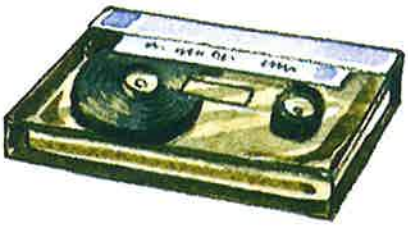

Tomhais.

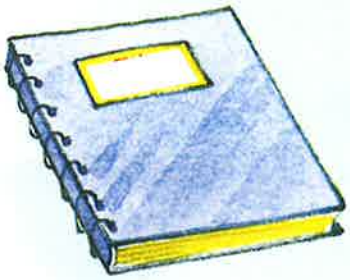

____ ciùban

____ ciùban

Cuir ✓ air an rud as truime.

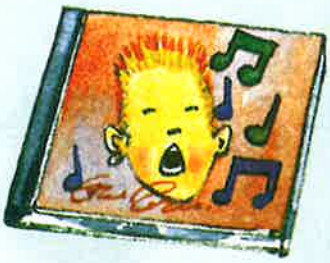

____ ciùban

____ ciùban

Cuir ✓ air an rud as aotruime.

Dèan dealbh de rud sa bheil mu 10 ciùban de chuideam.

Cuir ✓ air an rud as motha a ghabhas de dh'uisge.

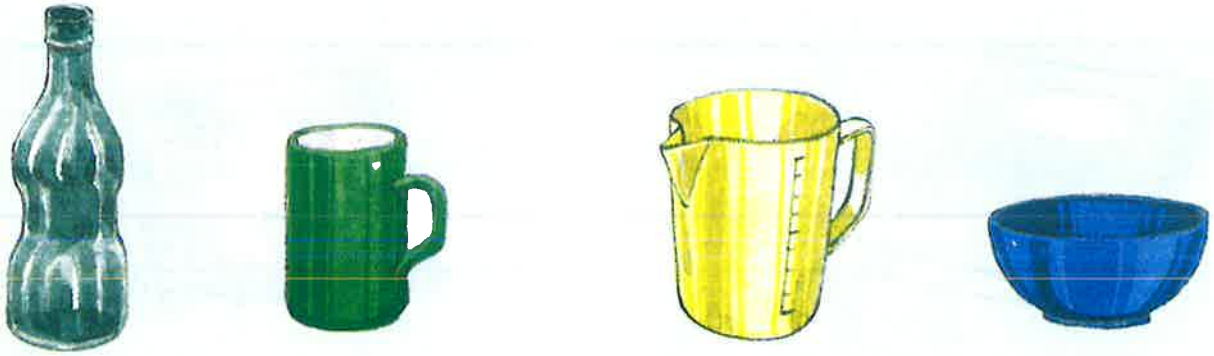

Cuir ✓ air an rud as motha a ghabhas de dh'uisge.

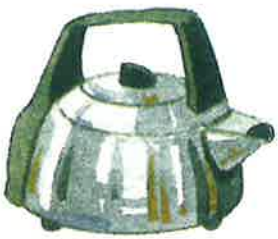

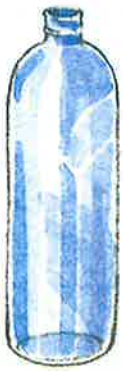

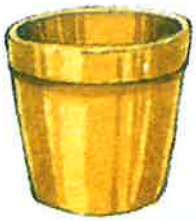

Cia mheud 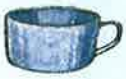 ?

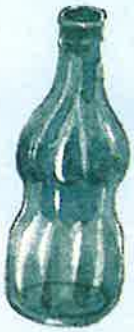

mu ☐ 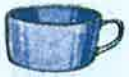

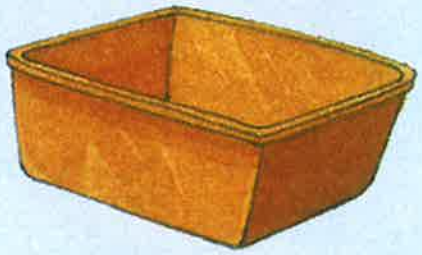

mu ☐ 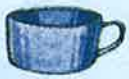

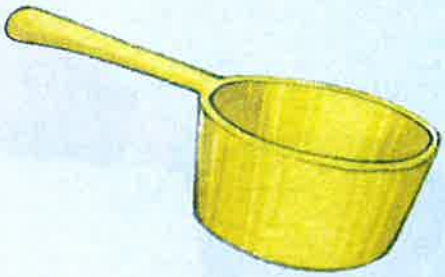

mu ☐ 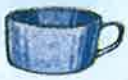

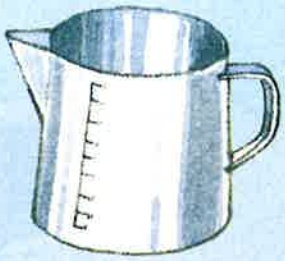

mu ☐ 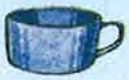

Cuir ✓ air an rud as lugha a ghabhas de dh'uisge.

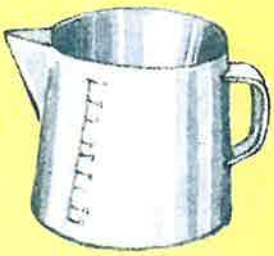

no

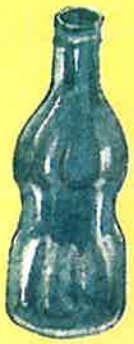

Cleachd 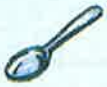 no 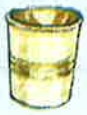 .

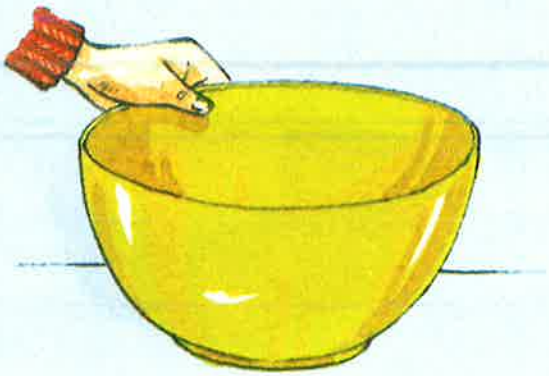

mu ☐ 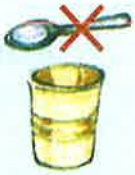

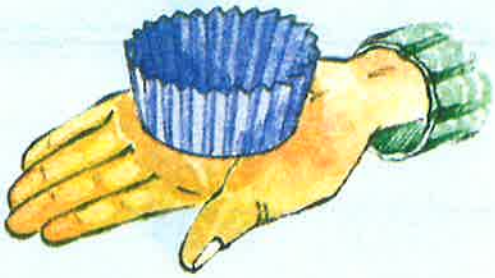

mu ☐ 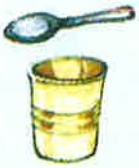

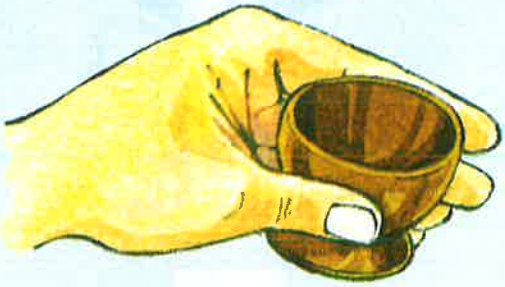

mu ☐ 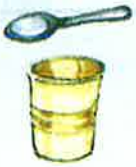

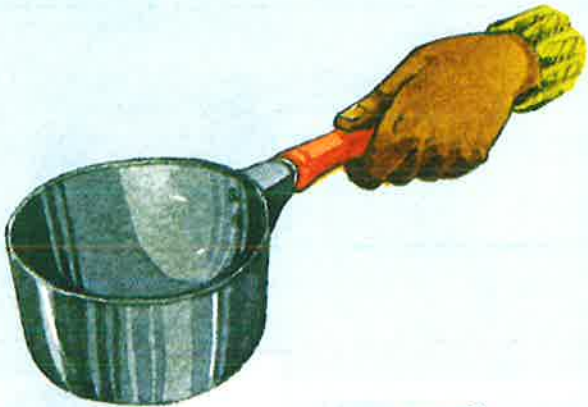

mu ☐ 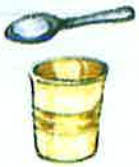

Cuir ✓ air an rud as motha a ghabhas de dh'uisge.

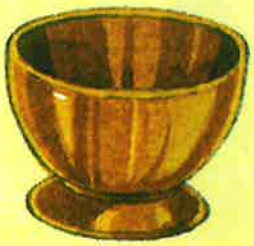

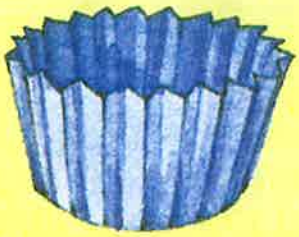

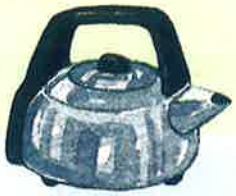

8 cupannan

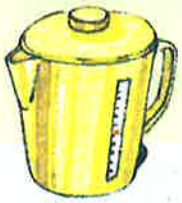

6 cupannan

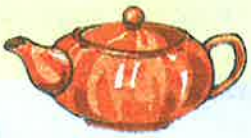

3 cupannan

Cia mheud cupa gu lèir?

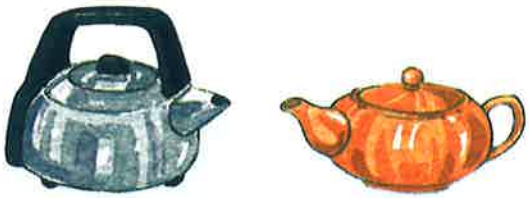

☐ cupannan

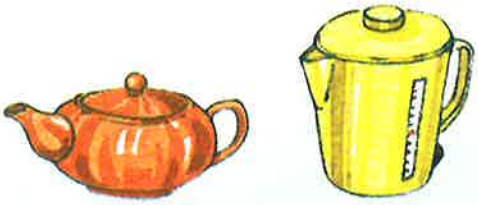

☐ cupannan

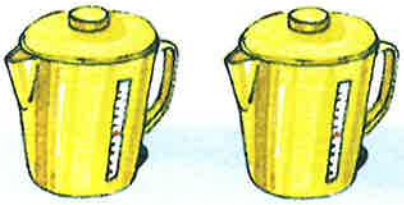

☐ cupannan

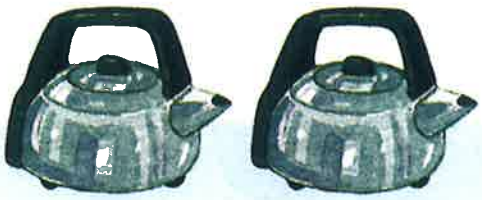

☐ cupannan

Cia mheud cupa **a bharrachd** a ghabhas an 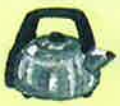 ?

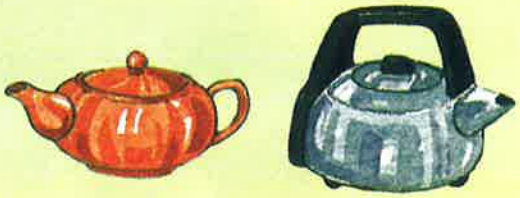

☐ a bharrachd

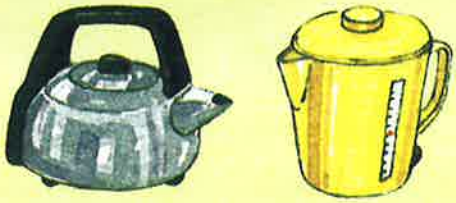

☐ a bharrachd

Cleachd cunntairean beaga 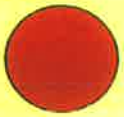 .

Cia mheud cunntair a dh'fheumas tu airson gach làrach a chòmhdach?

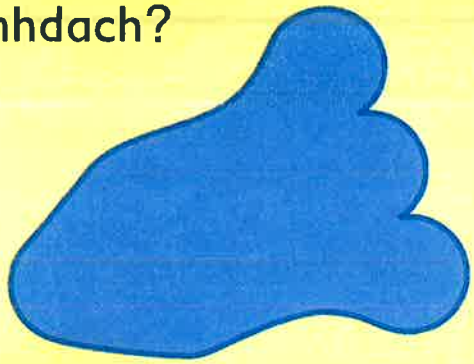

mu _____ cunntairean

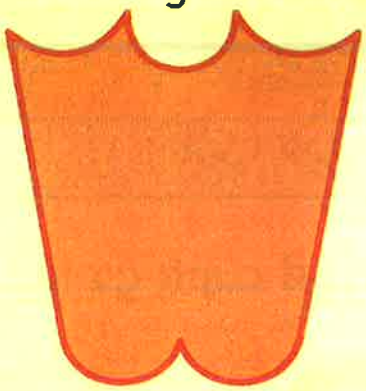

mu _____ cunntairean

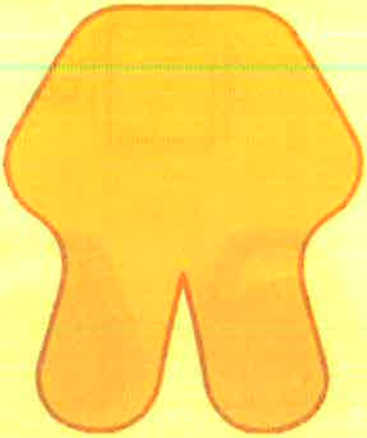

mu _____ cunntairean

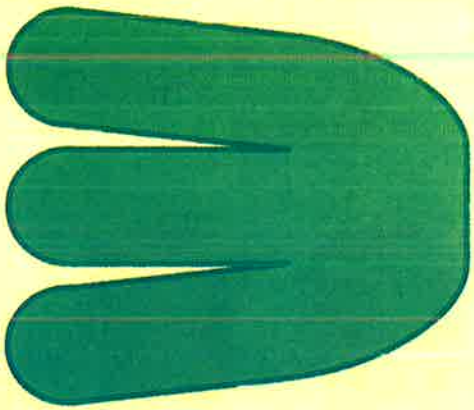

mu _____ cunntairean

Dè an làrach a tha a' còmhdach

- an fharsaingeachd as motha? _____
- an fharsaingeachd as lugha? _____

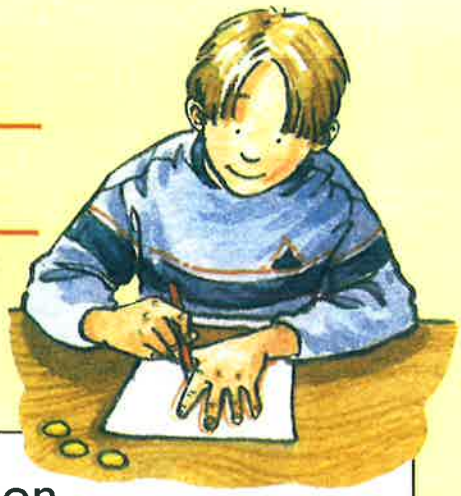

Cia mheud cunntair a dh'fheumas tu airson làrach do làimh a chòmhdach? mu _____ cunntairean

Sgrìobh farsaingeachd gach cumadh.

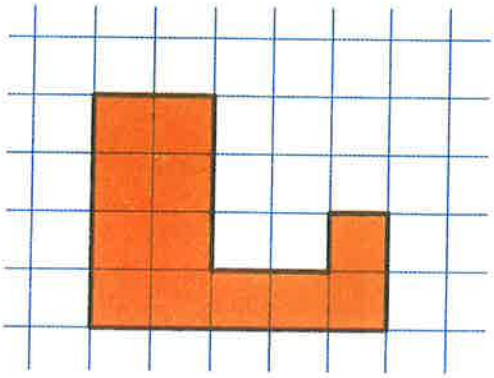

_____ ceàrnagan

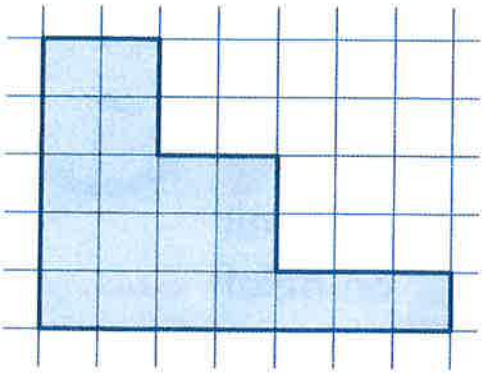

_____ ceàrnagan

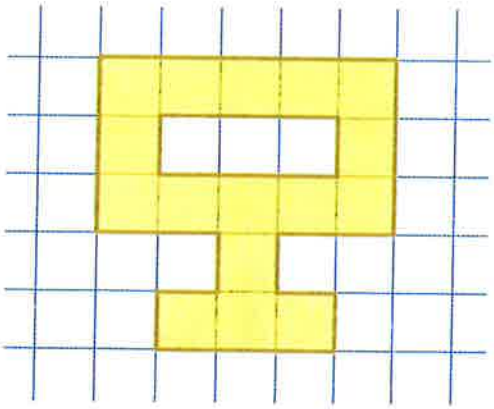

_____ ceàrnagan

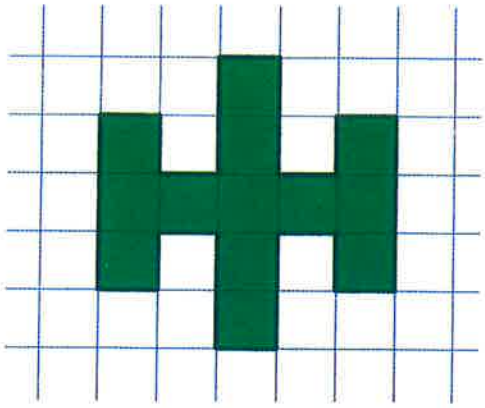

_____ ceàrnagan

Cuir ✓ air a' chumadh leis an fharsaingeachd as motha.
Cuir ✗ air a' chumadh leis an fharsaingeachd as lugha.

Dèan dealbh agus cuir dath air cumaidhean le farsaingeachd de:

8 ceàrnagan

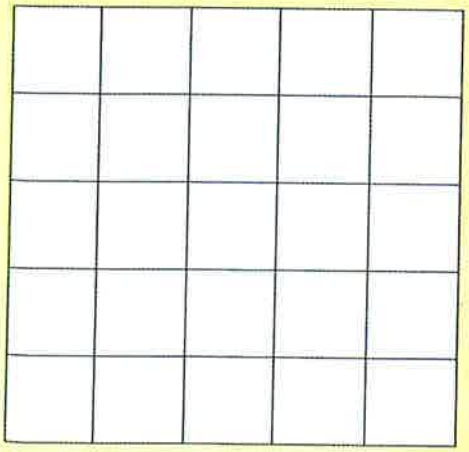

12 ceàrnagan

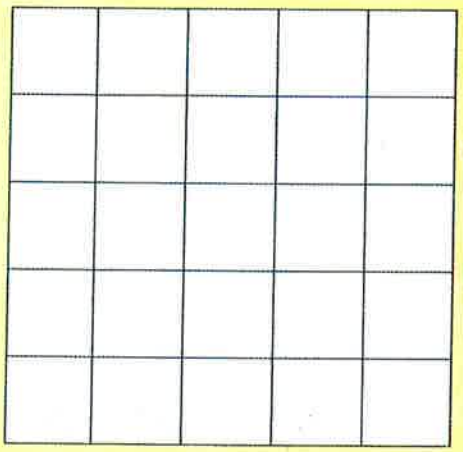

20 ceàrnag.

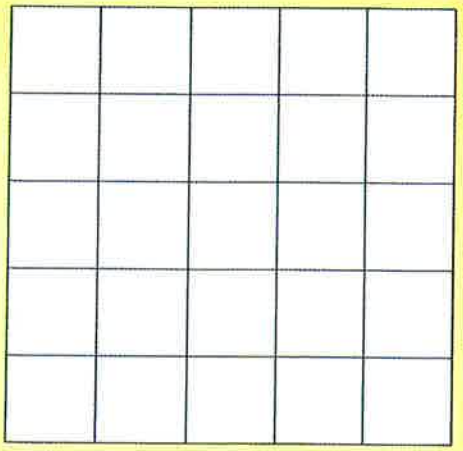

Sgrìobh gach uair.

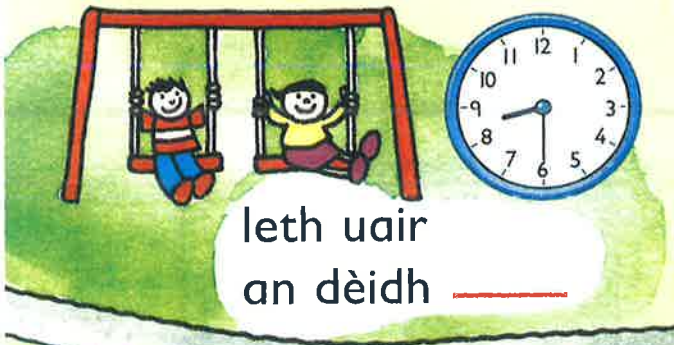

leth uair an dèidh _____

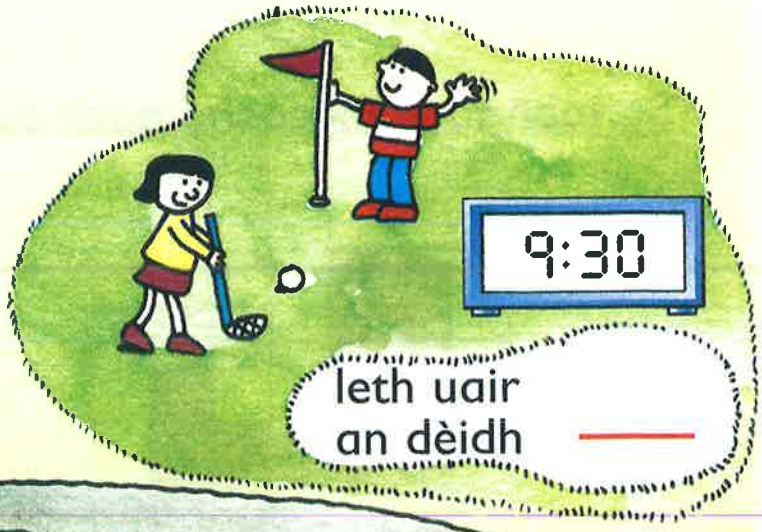

leth uair an dèidh _____

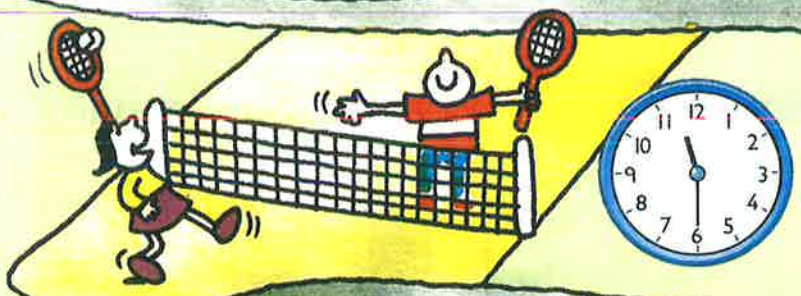

leth uair an dèidh _____

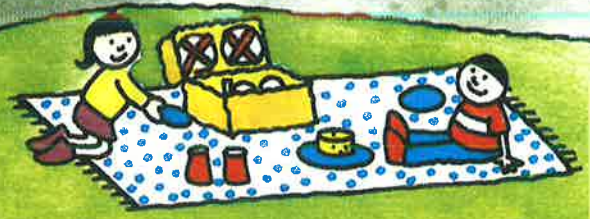

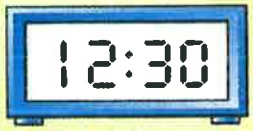

leth uair an dèidh _____

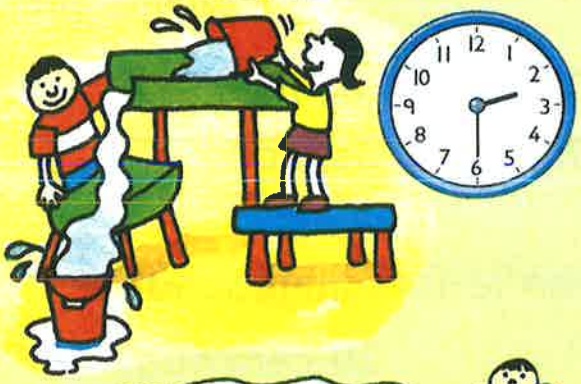

leth uair an dèidh _____

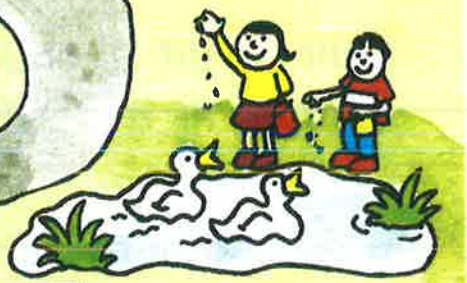

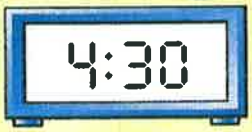

leth uair an dèidh _____

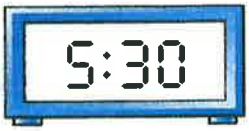

leth uair an dèidh _____

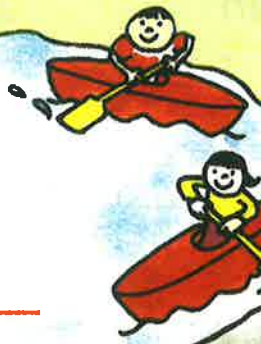

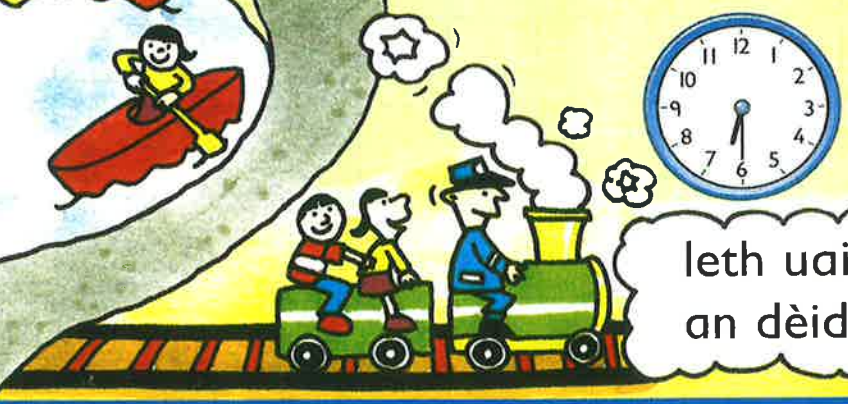

leth uair an dèidh _____

Maids.

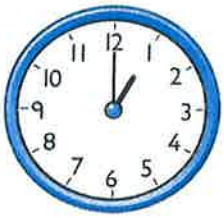

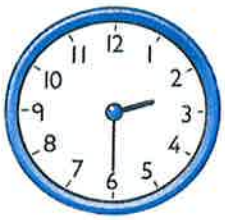

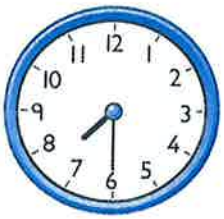

leth uair an dèidh 2

uair

leth uair an dèidh 6

leth uair an dèidh 7

aon uair deug

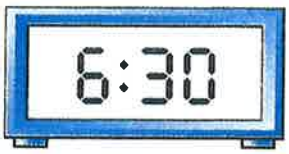

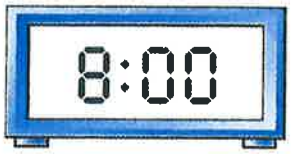

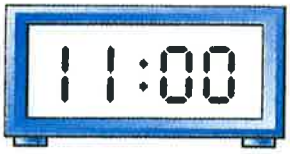

8 uairean

Maids le dathan.

leth uair an dèidh 12

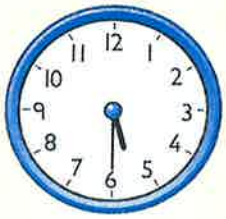

10 uairean

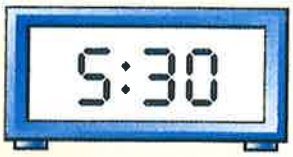

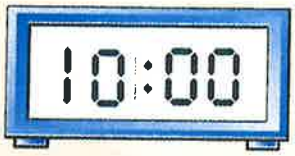

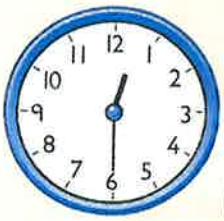

leth uair an dèidh 5

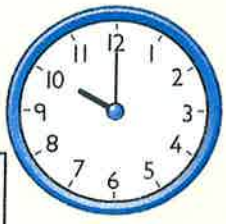

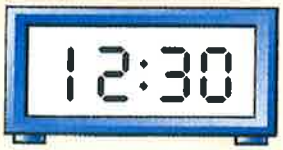

Sgrìobh gach uair.

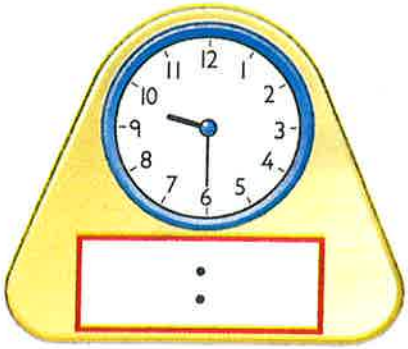

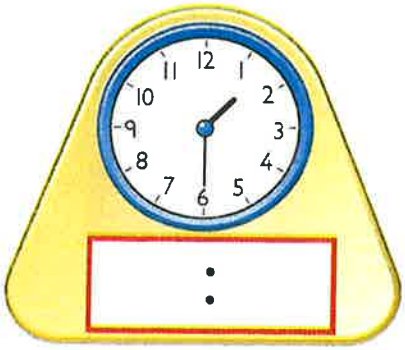

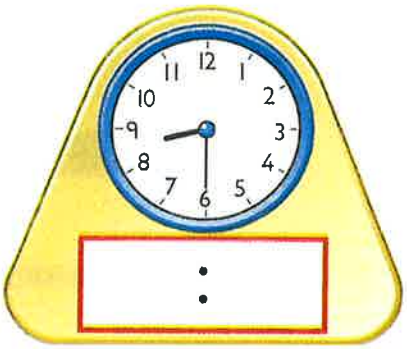

Sgrìobh an uair

uair a thìde an dèidh

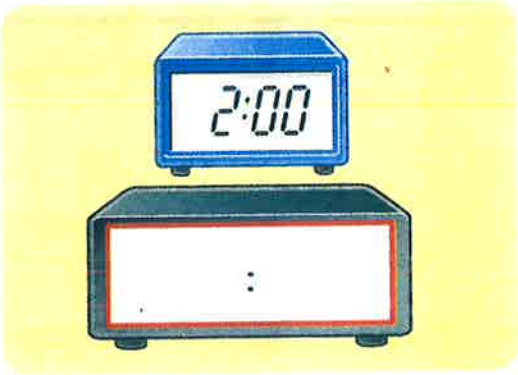

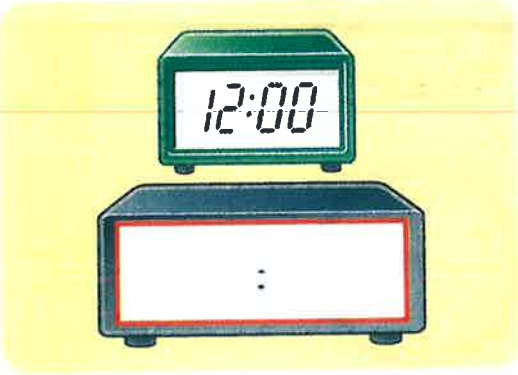

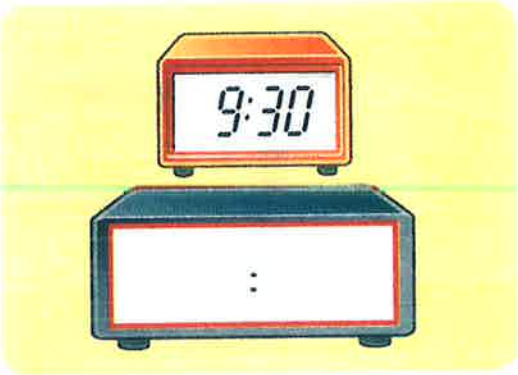

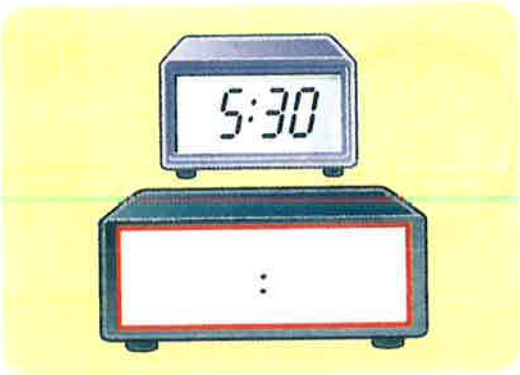

uair a thìde ro

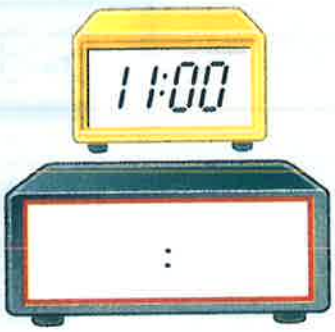

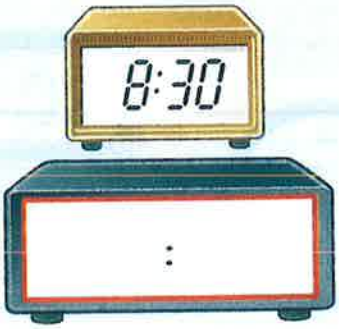

2 uair a thìde ro

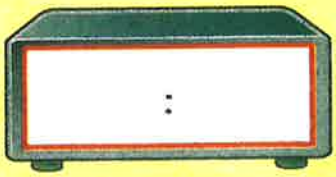

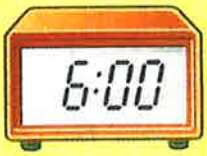

2 uair a thìde an dèidh

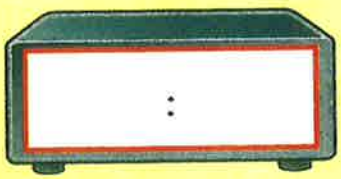

Cuir dath.

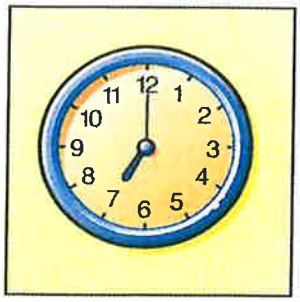

uair a thìde an dèidh

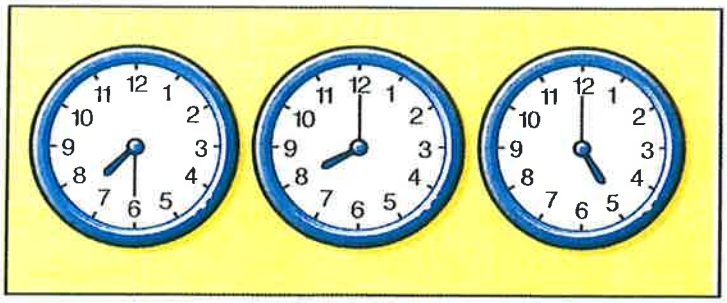

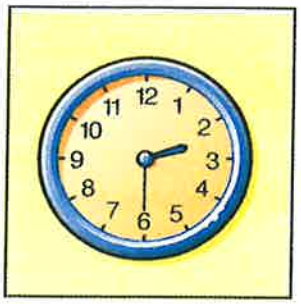

2 uair a thìde an dèidh

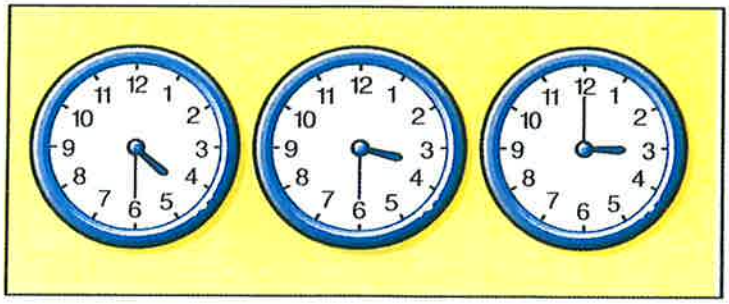

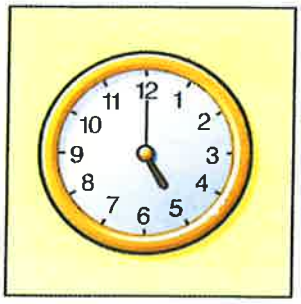

uair a thìde ro

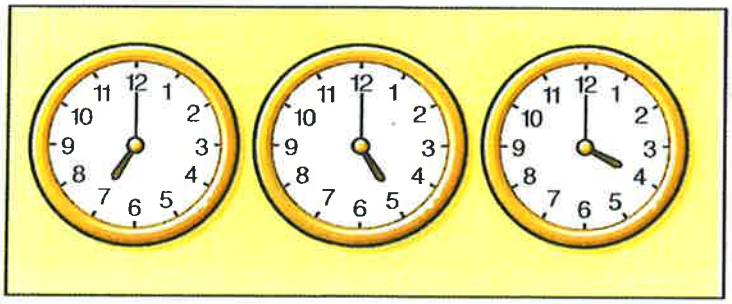

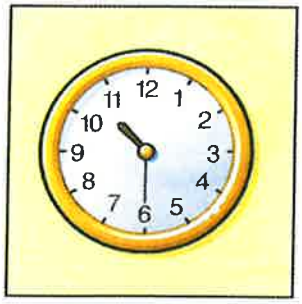

2 uair a thìde ro

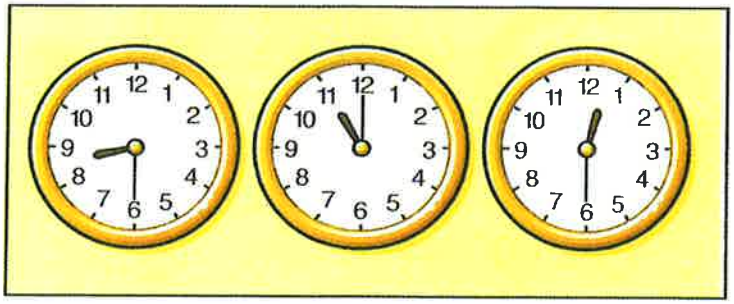

3 uairean a thìde ro

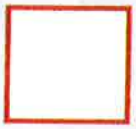

uairean

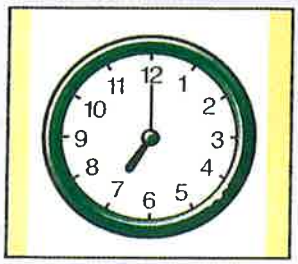

3 uairean a thìde an dèidh

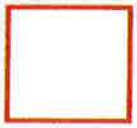

uairean

toiseach

crìoch

5:00

6:00

uair a thìde

7:30

10:30

uairean
a thìde

10:30

12:30

uair
a thìde

uairean

uairean
a thìde

uair
dheug

leth uair
an dèidh

uair a
thìde

leth uair
an dèidh

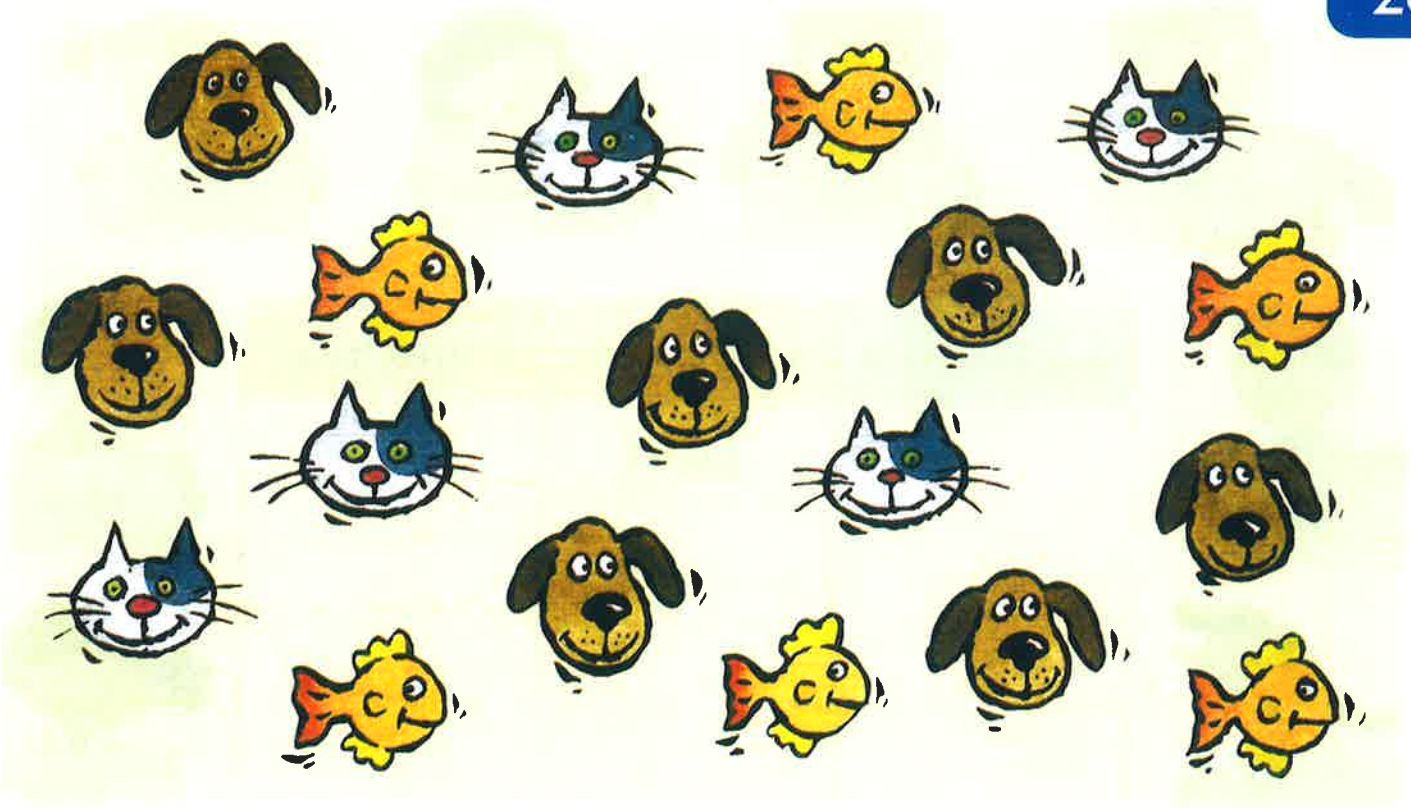

Cia mheud? 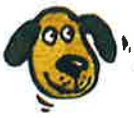 ____ 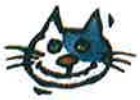 ____ 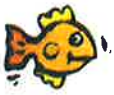 ____

Peataichean

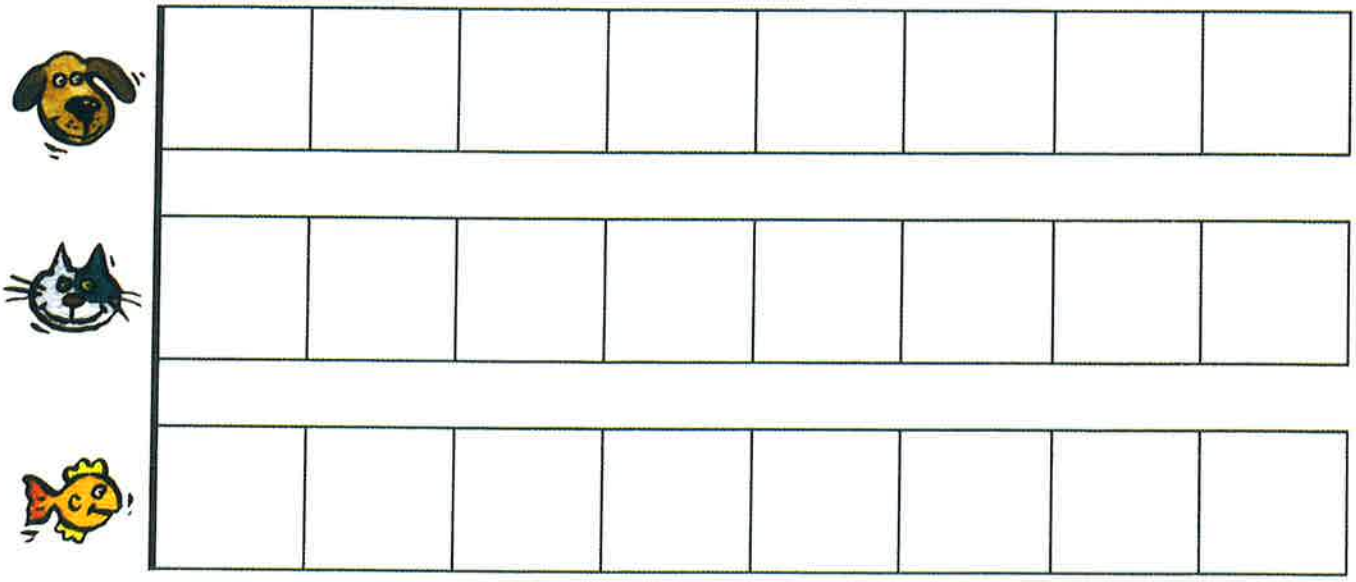

Cia mheud 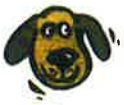 a bharrachd air 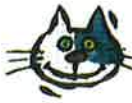 ? ____

Cia mheud 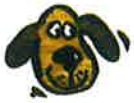 a bharrachd air 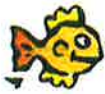 ? ____

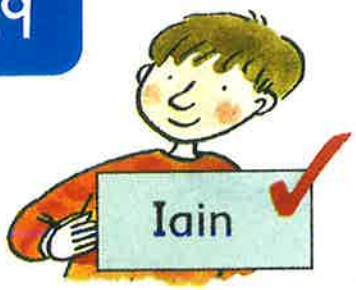

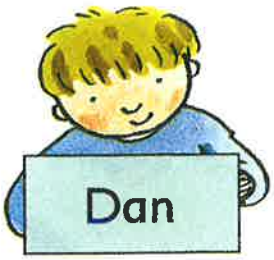

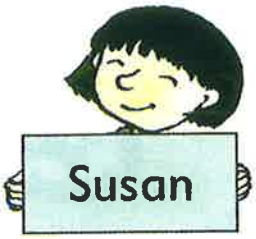

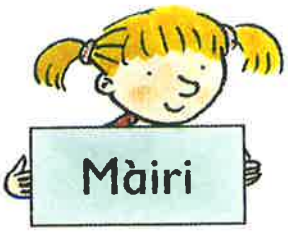

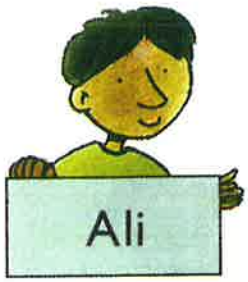

3 litrichean	4 litrichean	5 litrichean
	Iain	

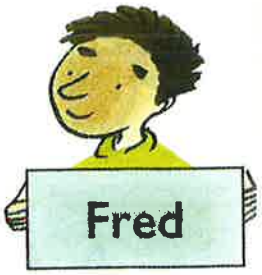

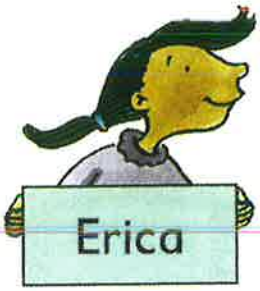

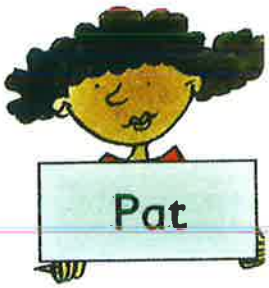

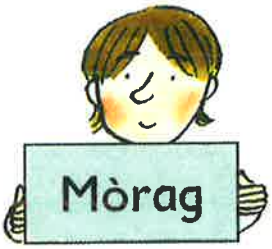

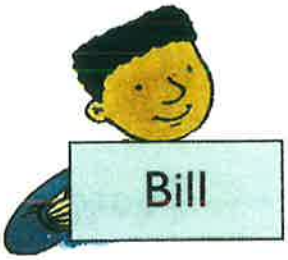

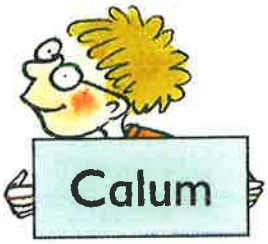

Cuir dath.

Litrichean anns na h-ainmean

Àireamh chloinne

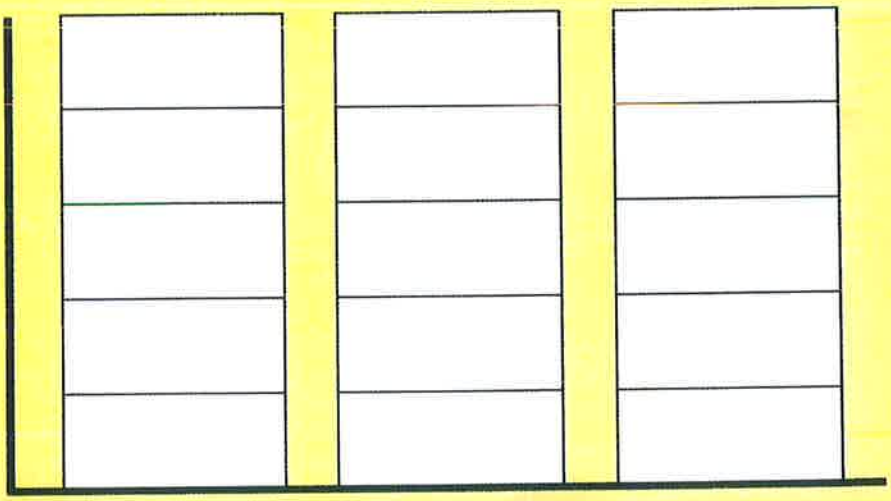

3 litrichean 4 litrichean 5 litrichean

Cuir 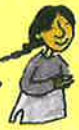 Salma sa chlàr. Cuir dath air a' ghraf.

Dinnearan

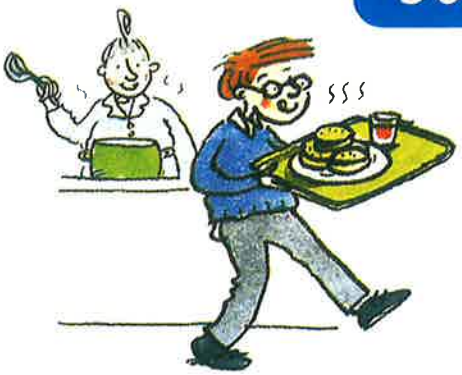

Àireamh chloinne

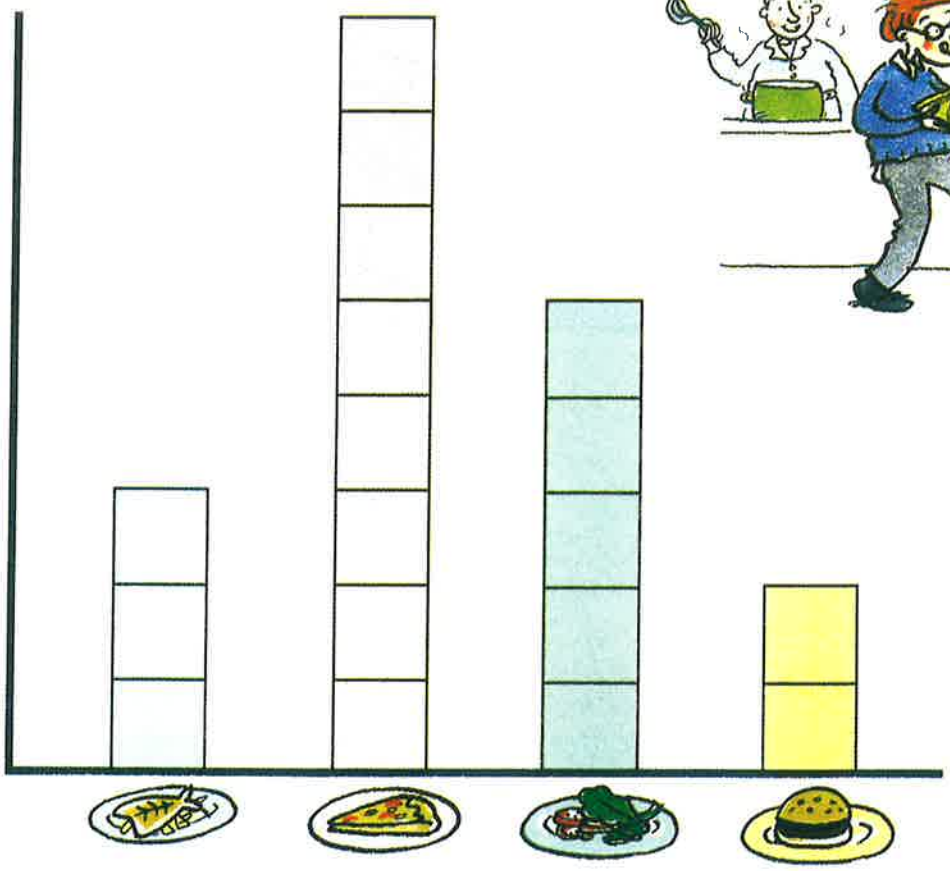

Cia mheud sgoilear a ghabh

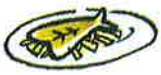 ___ 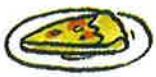 ___ 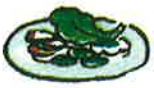 ___ 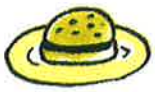 ___ ?

Cia mheud sgoilear a ghabh dinnear? ___

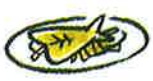

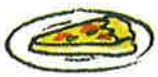

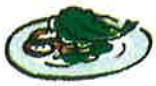

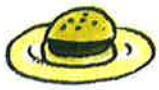

Cuir ✓ air an dinnear a ghabh a' chuid as motha.

Cia mheud sgoilear a bharrachd a ghabh

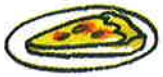 na 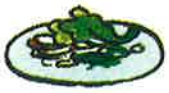 ___ 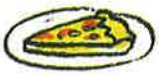 na 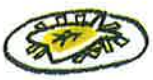 ___ ?

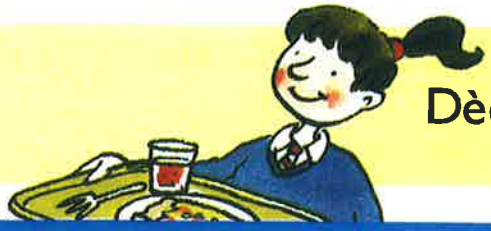

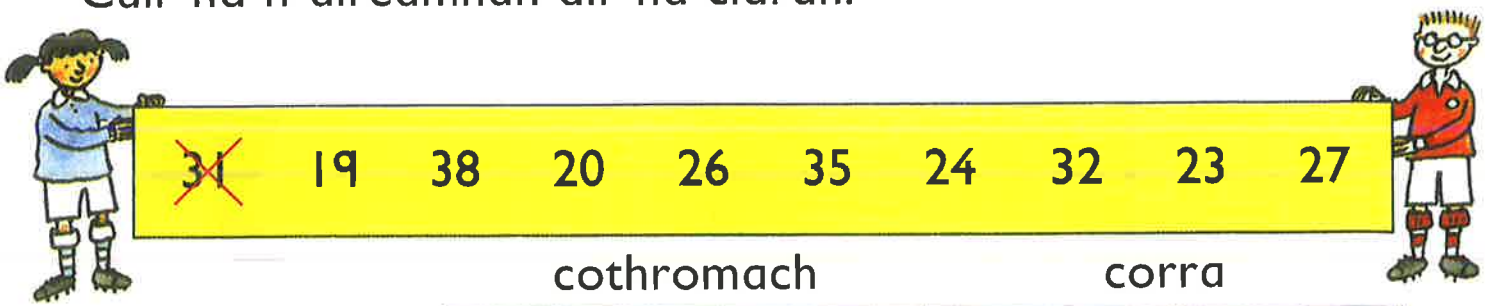

Dèan graf dhinnearan dhen chlas agad.

Cuir na h-àireamhan air na clàran.

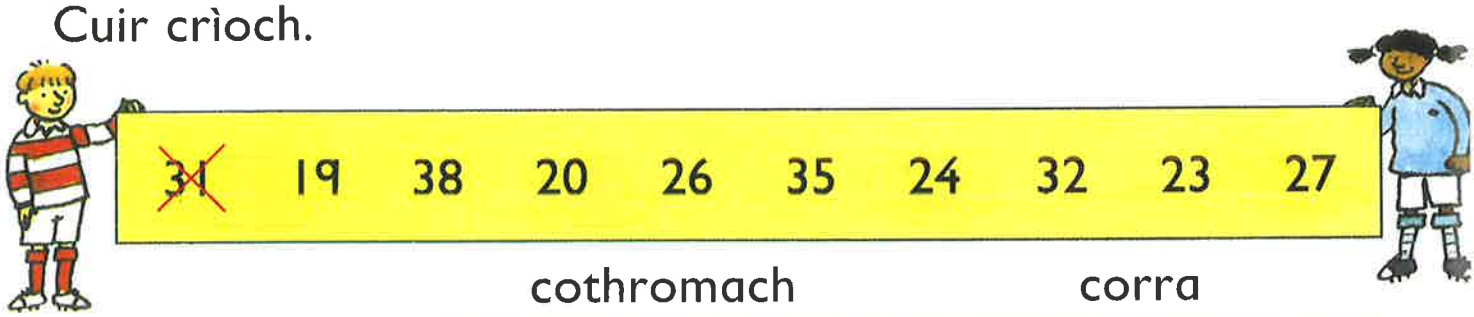

cothromach	corra
	31

Cuir crìoch.

	cothromach	corra
àireamhan nas lugha na 25		
àireamhan nach eil nas lugha na 25		31

A' làimhseachadh dàta: Diagraman Carroll

Foillsichearan Foghlaim Heinemann, Halley Court, Jordan Hill, Oxford OX2 8EJ
© Scottish Primary Mathematics Group
a' chiad fhoillseachadh 2000
A' chiad fhoillseachadh anns a' Ghàidhlig le Stòrlann Nàiseanta na Gàidhlig às leth Riaghaltas na h-Alba.
Air ath-fhoillseachadh ann an 2005, 2012, 2015.
© na Gàidhlig Stòrlann Nàiseanta na Gàidhlig
Na còraichean uile glèidhte. Chan fhaodar pàirt sam bith dhen leabhar seo ath-riochdachadh ann an cruth sam bith gun chead ro-làimh ann an sgrìobhadh bho Stòrlann Nàiseanta na Gàidhlig.
Tha Stòrlann Nàiseanta na Gàidhlig a' faighinn taic bho Bhòrd na Gàidhlig.
ISBN: 978-1-907054-57-0